Tens and Ones

Circle ten. How many tens and ones?

1.

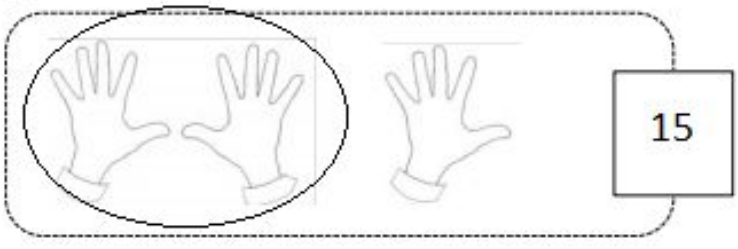

15

is the same as

__1__ ten and __5__ ones.

2.

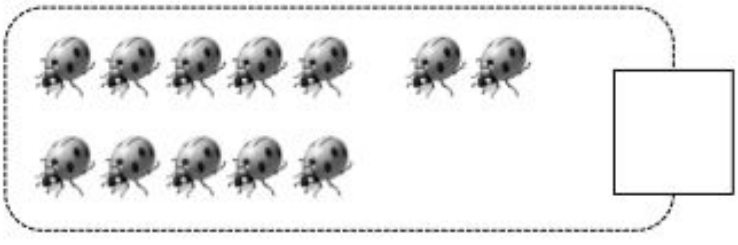

is the same as

_____ ten and _____ ones.

3.

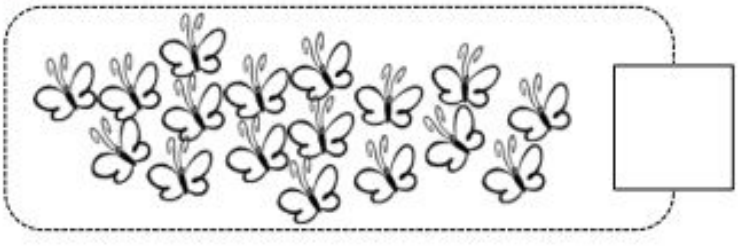

is the same as

_____ one and _____ tens.

4.

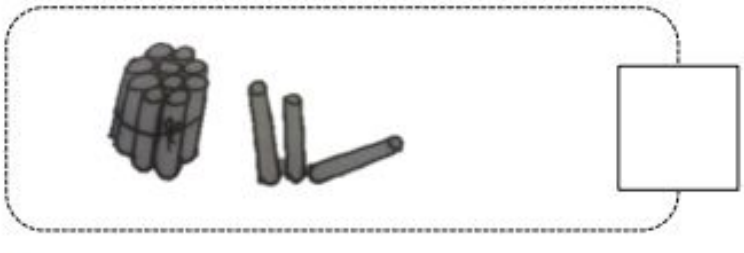

is the same as

_____ ten and _____ ones.

5.

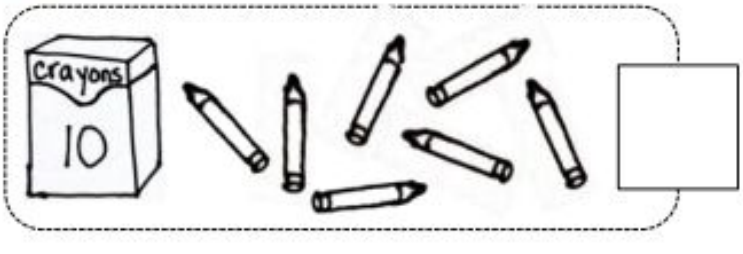

is the same as

_____ ten and _____ ones.