Rotation Worksheets

1.

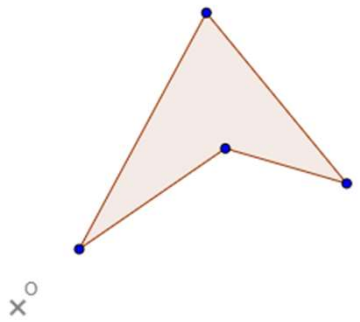

Rotate the figure 180 degrees counterclockwise around the center O.

2.

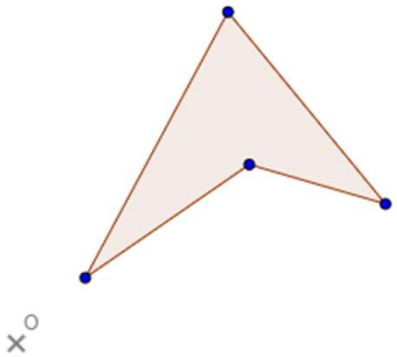

Rotate the figure 270 degrees counterclockwise around the center O.

Rotation Worksheets

1.

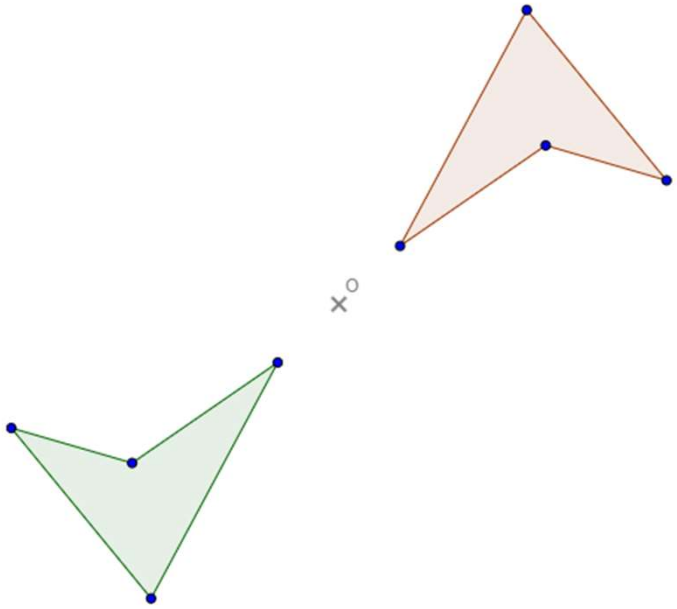

Rotate the figure 180 degrees counterclockwise around the center O.

2.

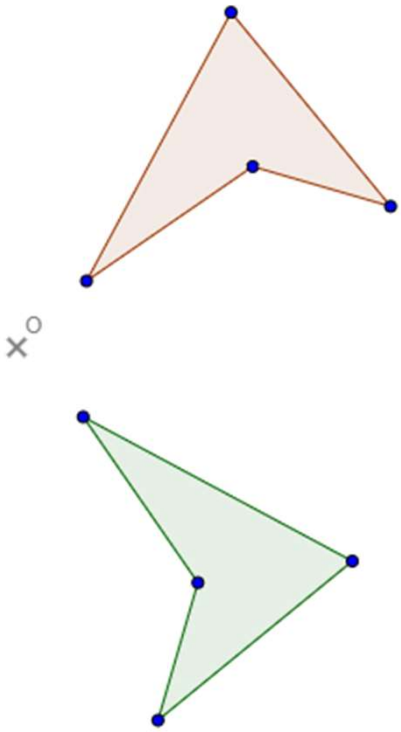

Rotate the figure 270 degrees counterclockwise around the center O.