Coordinate Geometry Worksheets

1.

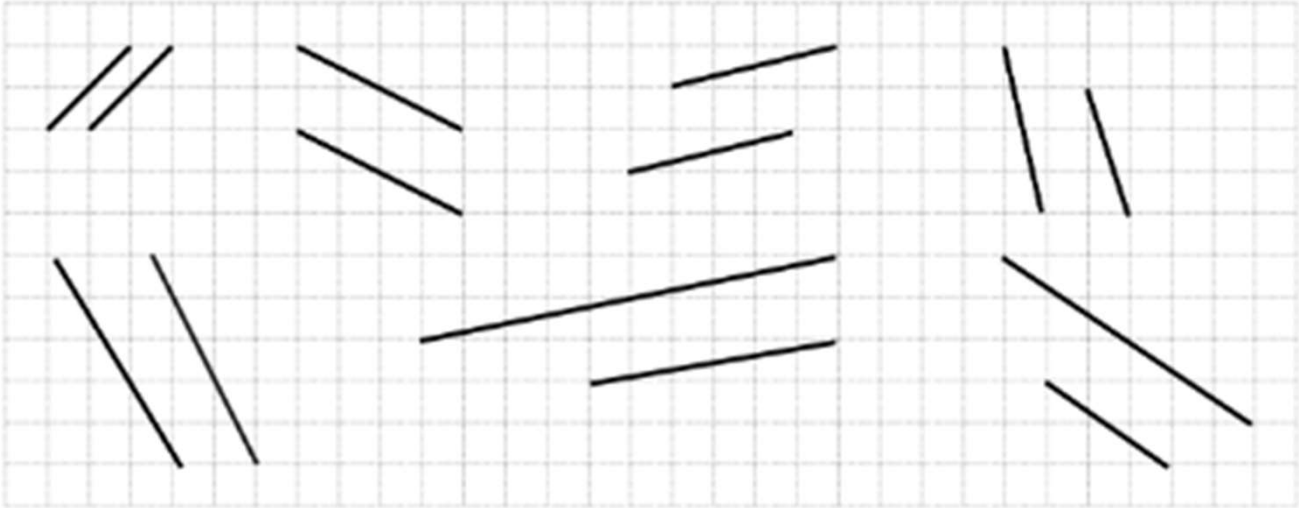

Circle the segments that are parallel.

2.

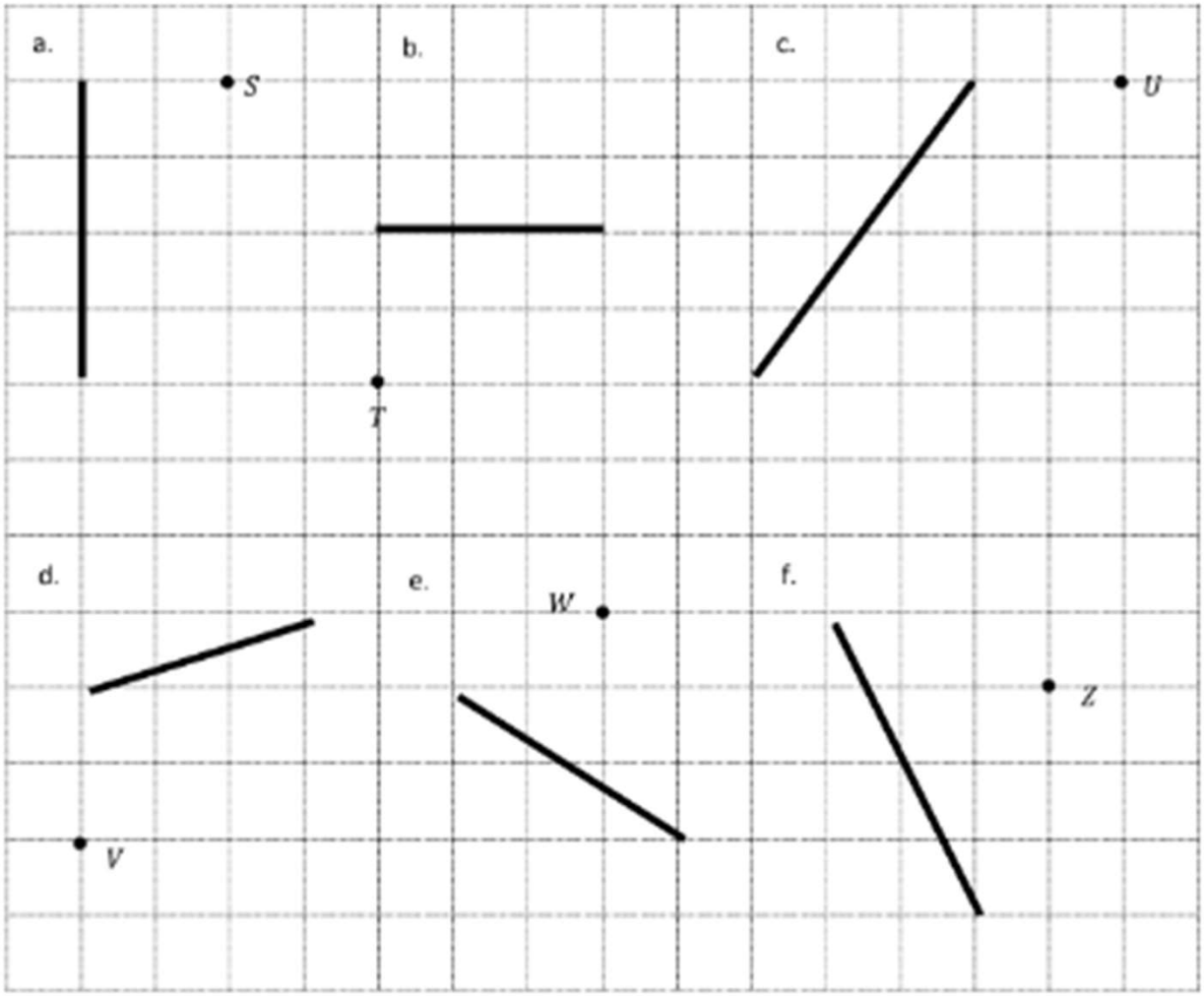

Use your straightedge to draw a segment parallel to each segment through the given point.

Go to onlinemathlearning.com for more free math resources

Coordinate Geometry Worksheets

1.

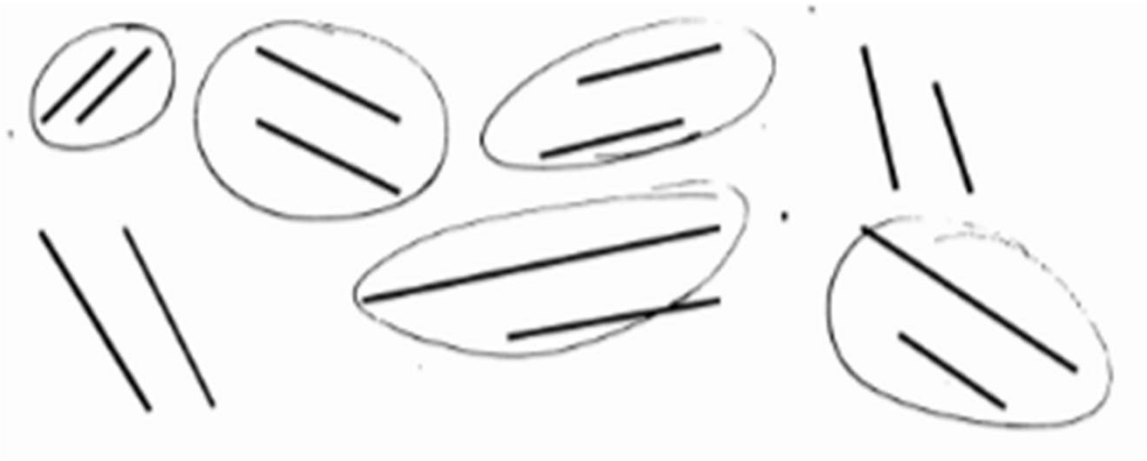

Circle the segments that are parallel.

2.

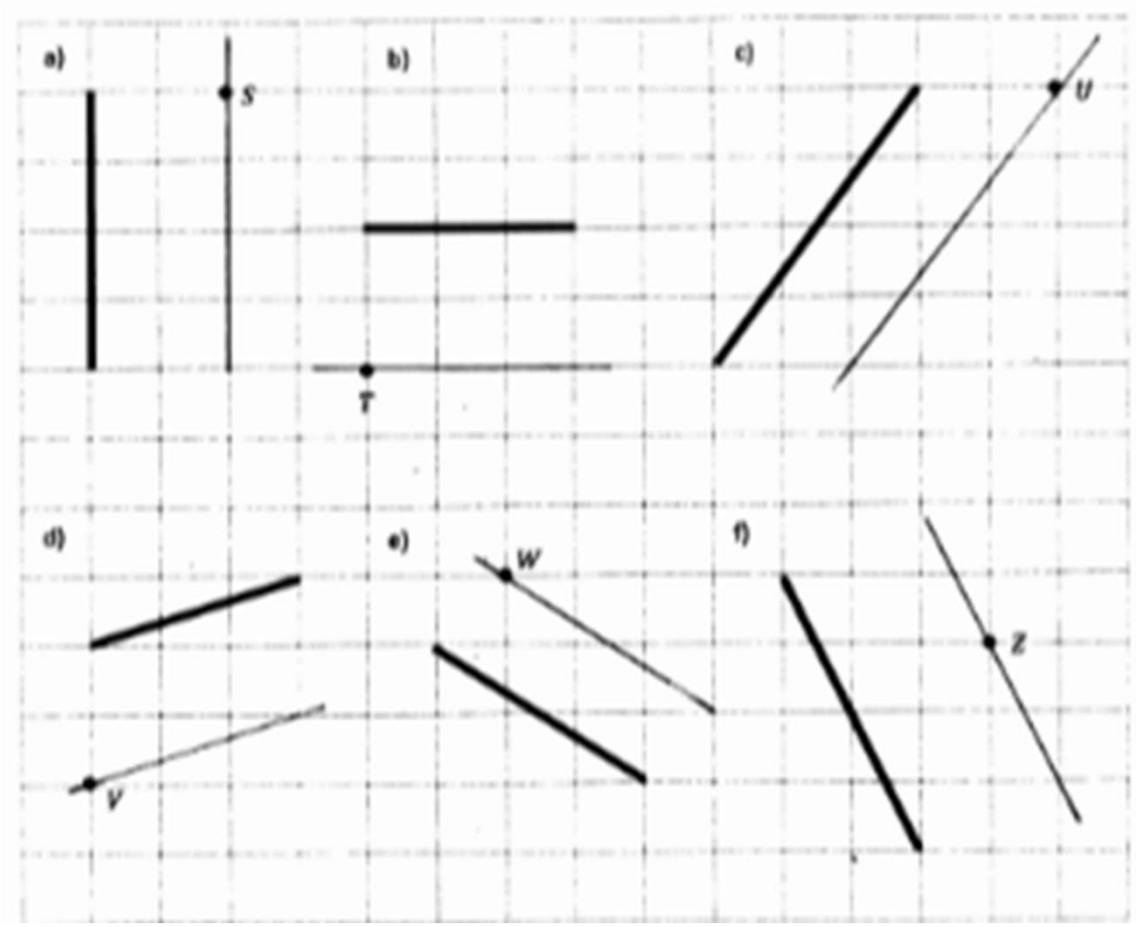

Use your straightedge to draw a segment parallel to each segment through the given point.

Go to onlinemathlearning.com for more free math resources