Ordered Pair Worksheets

1.

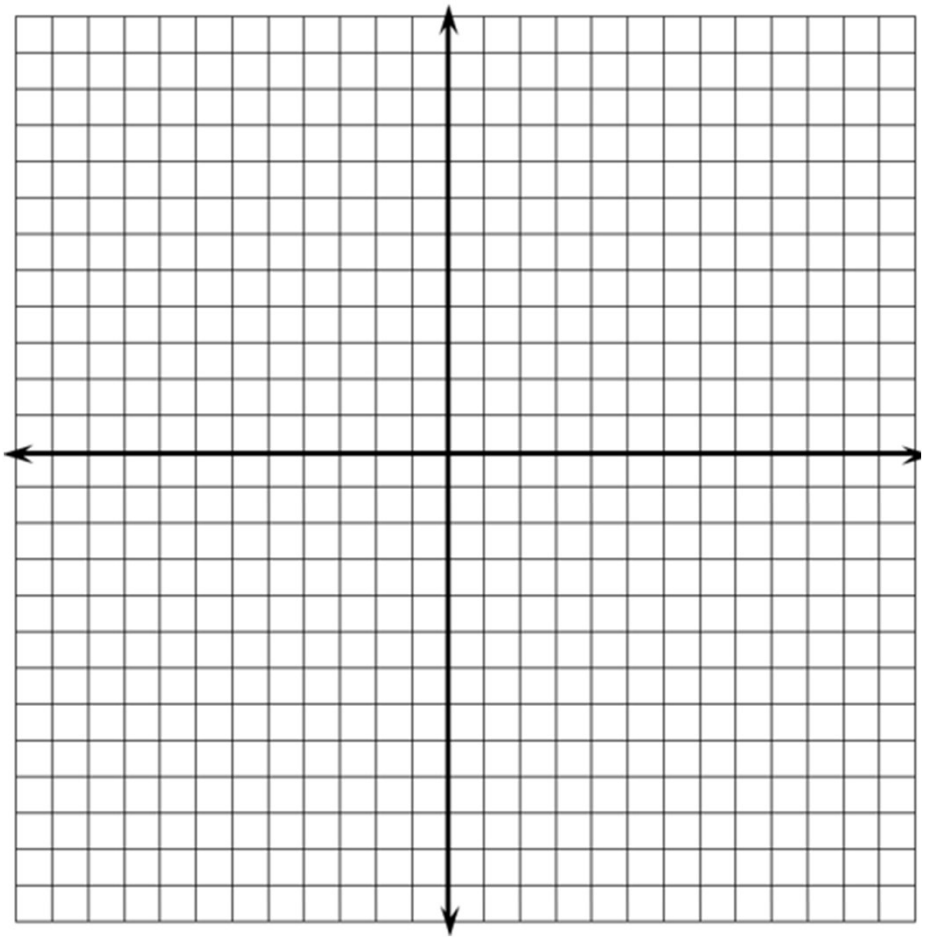

Locate and label each point described by the ordered pairs below. Indicate which of the quadrants the points lie in.

a. $(7, 2)$

b. $(3, -4)$

c. $(1, -5)$

d. $(-3, 8)$

e. $(-2, -1)$

Ordered Pair Worksheets

1.

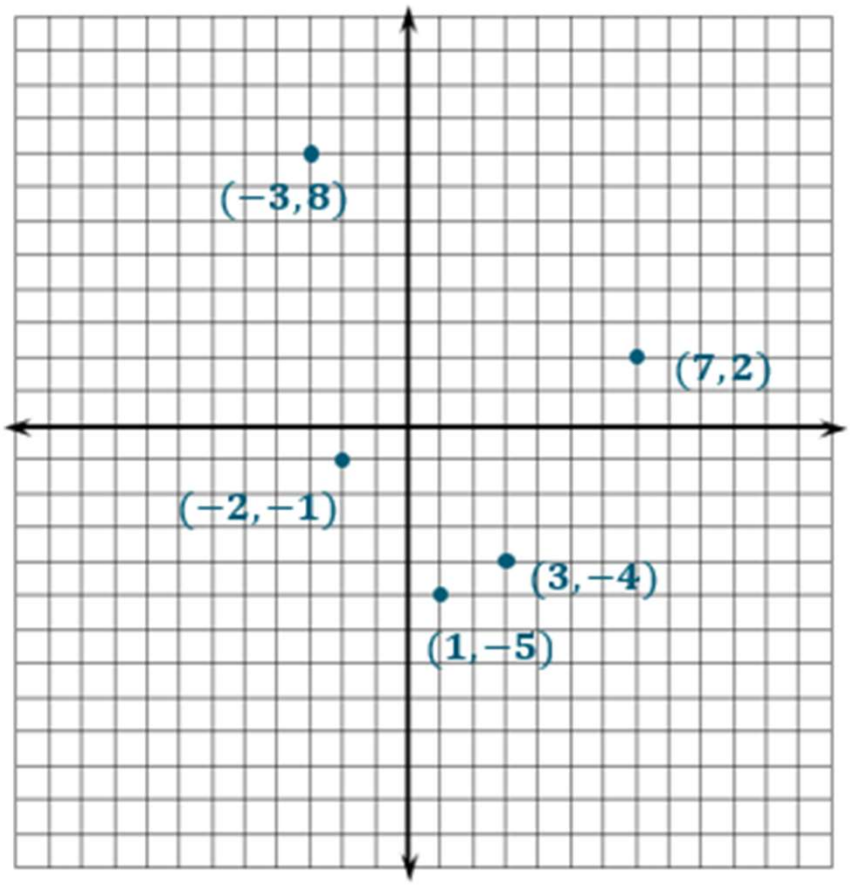

Locate and label each point described by the ordered pairs below. Indicate which of the quadrants the points lie in.

a. $(7, 2)$

Quadrant I

b. $(3, -4)$

Quadrant IV

c. $(1, -5)$

Quadrant IV

d. $(-3, 8)$

Quadrant II

e. $(-2, -1)$

Quadrant III