Represent Equal Groups as Multiplication

Fill in the blanks.

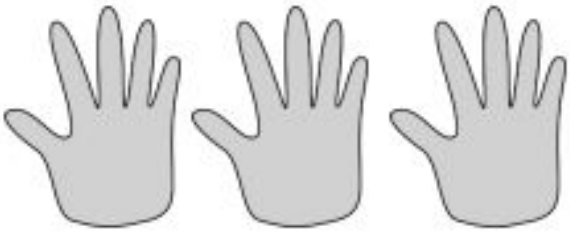

a. 3 groups of five = _____

3 fives = _____

3 × 5 = _____

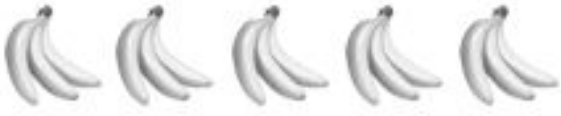

b. 3 + 3 + 3 + 3 + 3 = _____

5 groups of three = _____

5 × 3 = _____

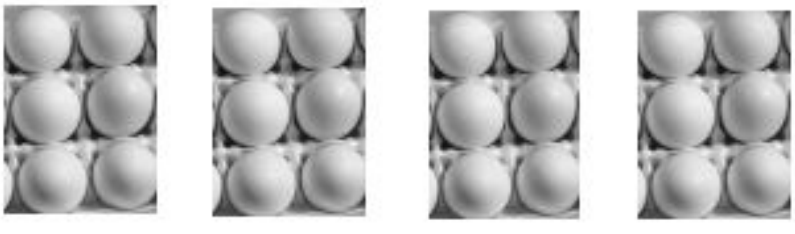

c. 6 + 6 + 6 + 6 = _____

_____ groups of six = _____

4 × _____ = _____

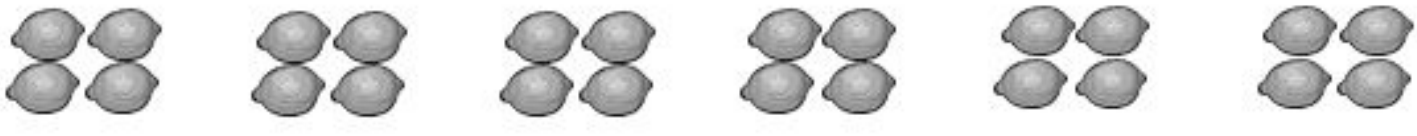

d. 4 + ____ + ____ + ____ + ____ + ____ = _____

6 groups of _____ = _____

6 × _____ = _____

Represent Equal Groups as Multiplication

Fill in the blanks.

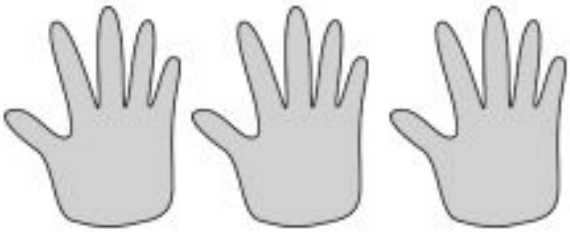

a. 3 groups of five = 15

3 fives = 15

3 × 5 = 15

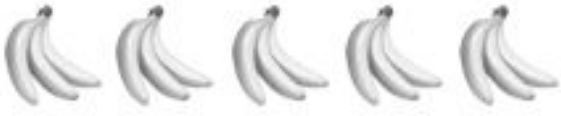

b. 3 + 3 + 3 + 3 + 3 = 15

5 groups of three = 15

5 × 3 = 15

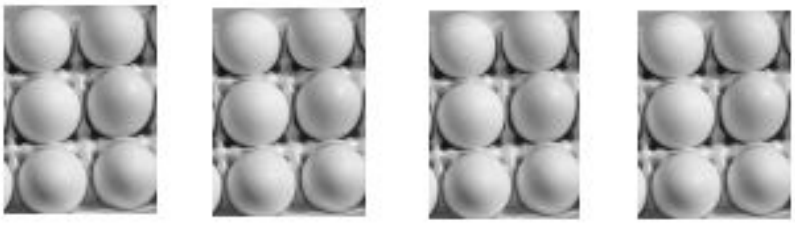

c. 6 + 6 + 6 + 6 = 24

4 groups of six = 24

4 × 6 = 24

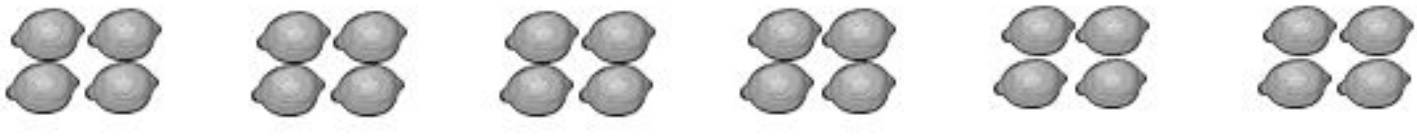

d. 4 + 4 + 4 + 4 + 4 + 4 = 24

6 groups of 4 = 24

6 × 4 = 24