More or Less

Count the objects in each line. Write how many in the box. Then, fill in the blanks below. Use your words *more than* to compare the numbers.

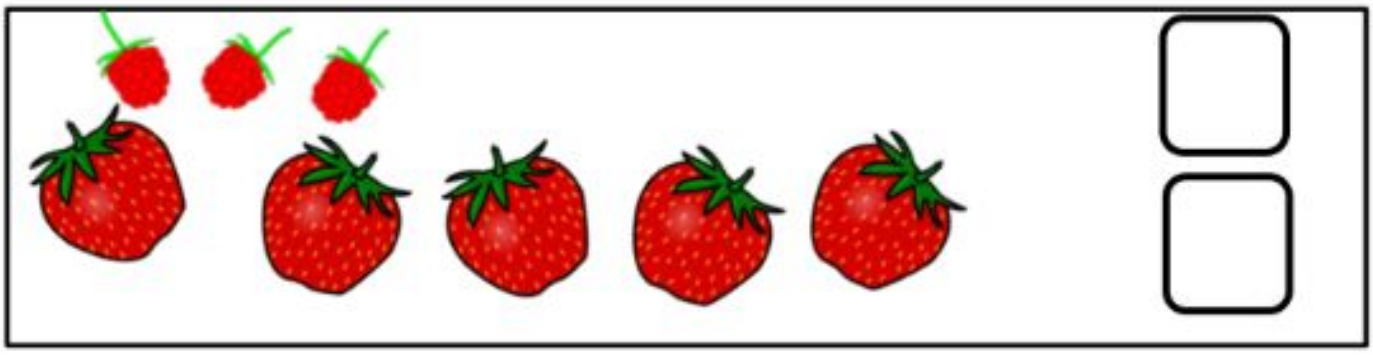

_____ is more than _____.

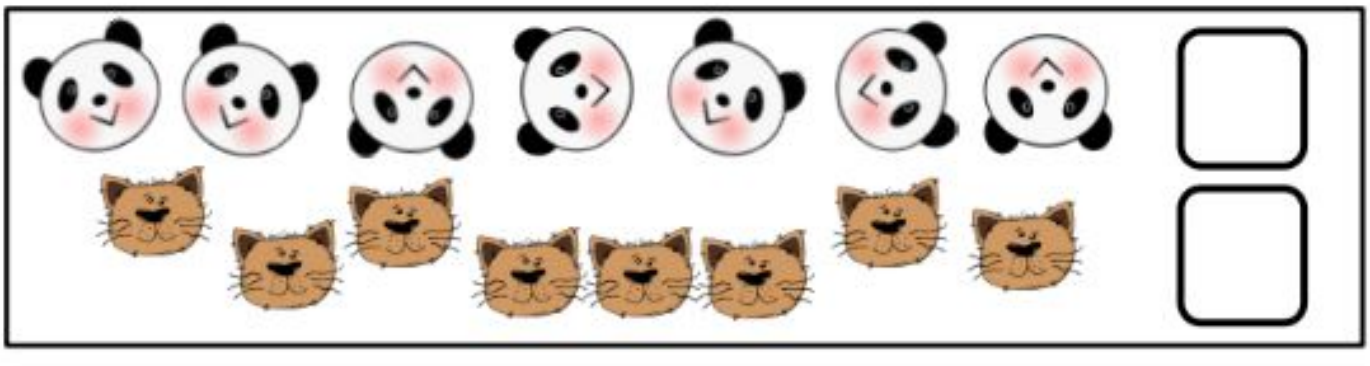

_____ is more than _____.

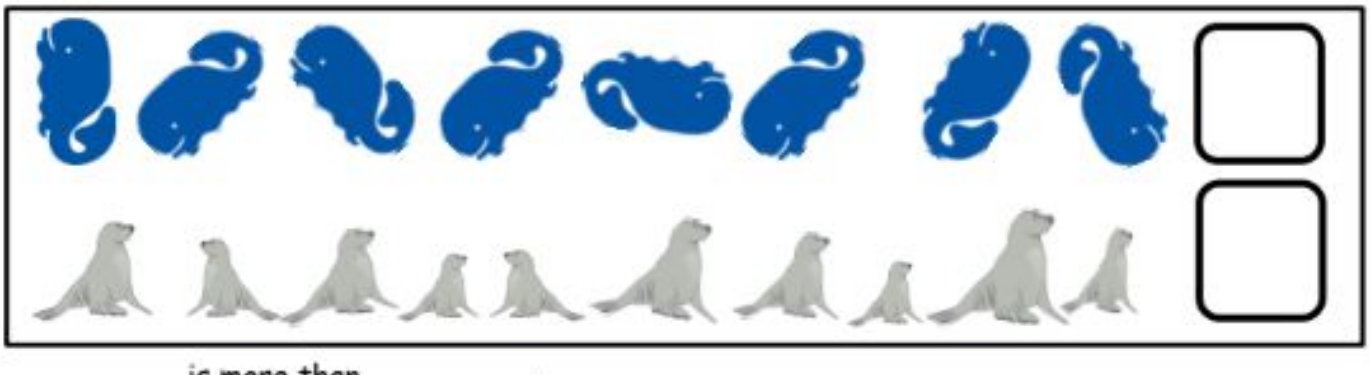

_____ is more than _____.

Go to onlinemathlearning.com for more worksheets