# More. Less or Same

Which has more? The 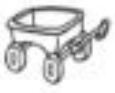 or 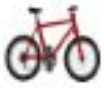 ?

Circle the set that has more.

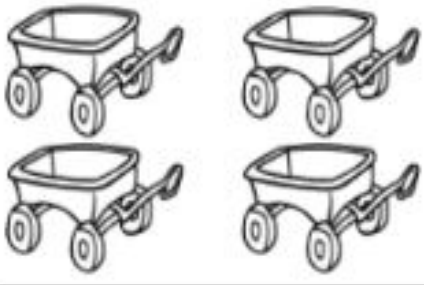

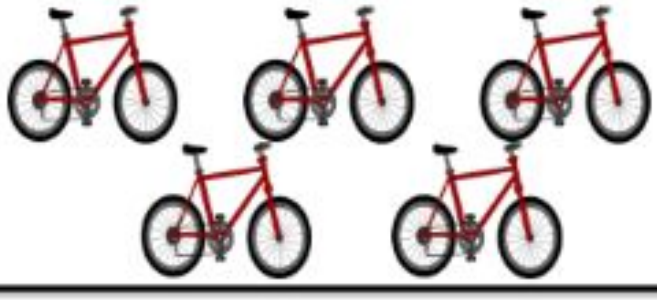

Which has fewer? The 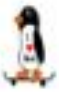 or 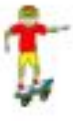 ?

Circle the set that has fewer.

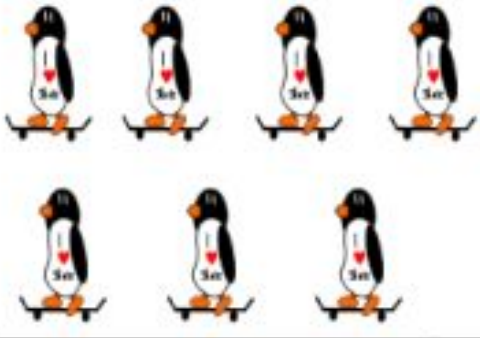

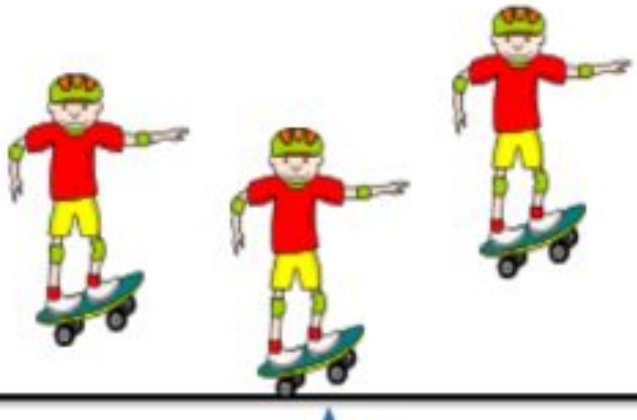

Which has fewer? The 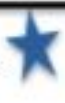 or 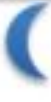 ?

Circle the set that has fewer.

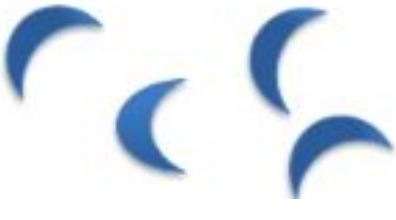

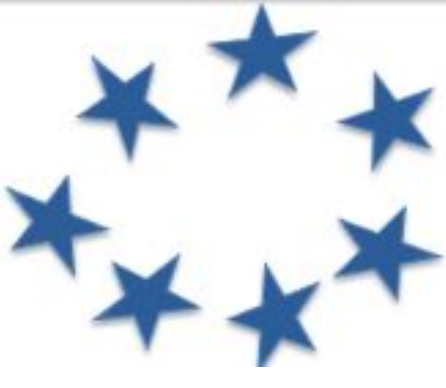

Go to [onlinemathlearning.com](onlinemathlearning.com) for more worksheets