Fraction Worksheets
(Unit Fractions)

Name _____ Date _____

1. Fill in the chart.

	Total Number of Equal Parts	Total Number of Equal Parts Shaded	Unit Form	Fraction
a. 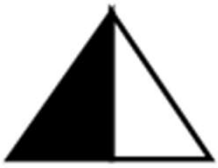				
b. 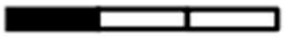				
c. 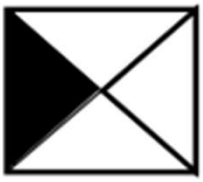				
d. 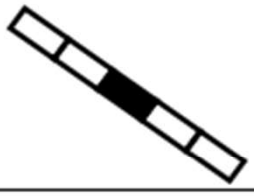				
e. 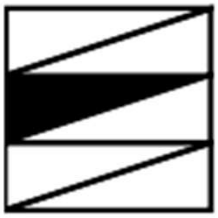				
f. 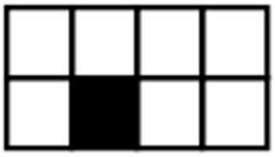				

Fraction Worksheets
(Unit Fractions)

	Total Number of Equal Parts	Total Number of Equal Parts Shaded	Unit Form	Fraction
a) 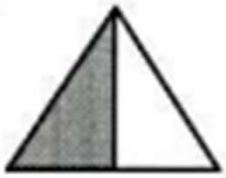	2	1	1 half	$\frac{1}{2}$
b) 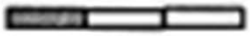	3	1	1 third	$\frac{1}{3}$
c) 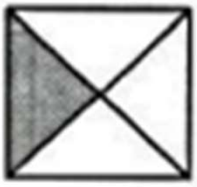	4	1	1 fourth	$\frac{1}{4}$
d) 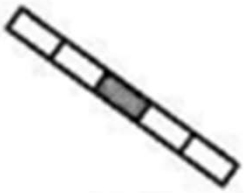	5	1	1 fifth	$\frac{1}{5}$
e) 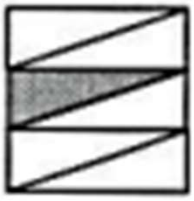	6	1	1 sixth	$\frac{1}{6}$
f) 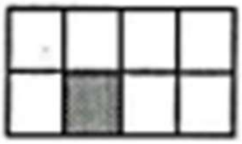	8	1	1 eighth	$\frac{1}{8}$