Graphs of Linear Inequalities

Match each inequality with its graph.

a) $2x - y$

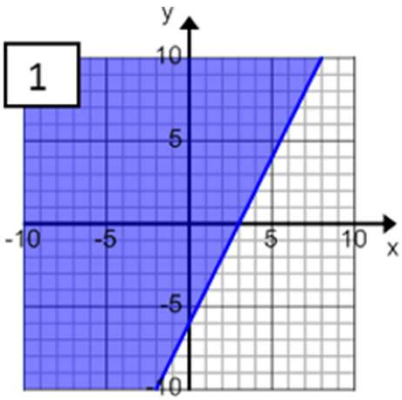

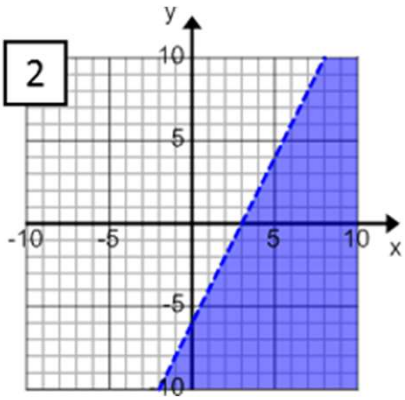

$b)\ y \leq 2x - 6$

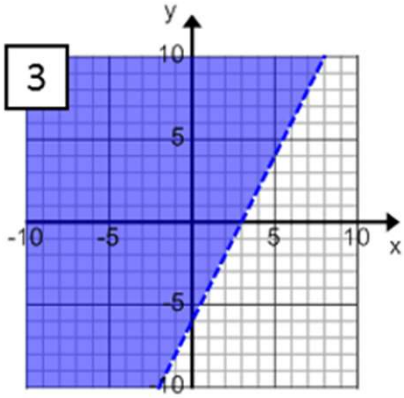

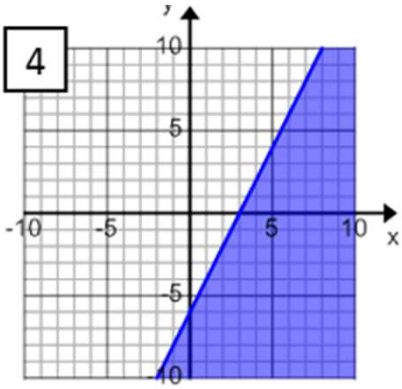

c) $2x < y + 6$

d) $2x - 6 \leq y$

Graphs of Linear Inequalities

Match each inequality with its graph.

a) $2x - y$

Graph 2

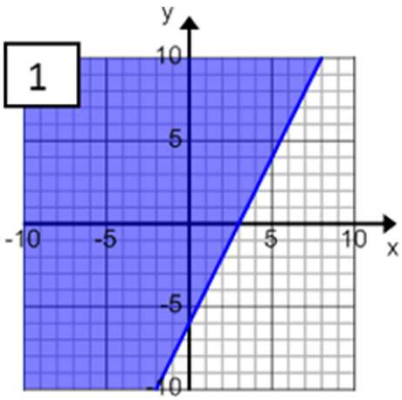

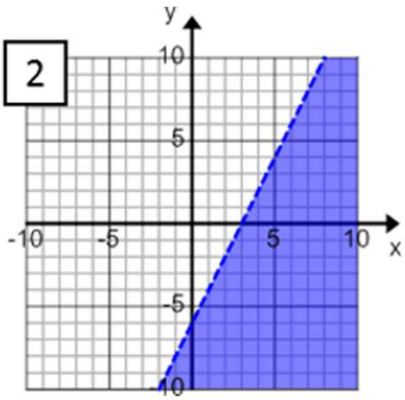

$b)\ y \leq 2x - 6$

Graph 4

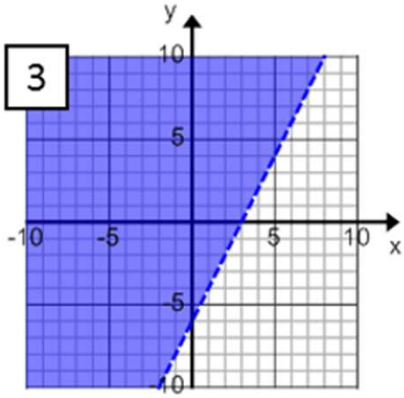

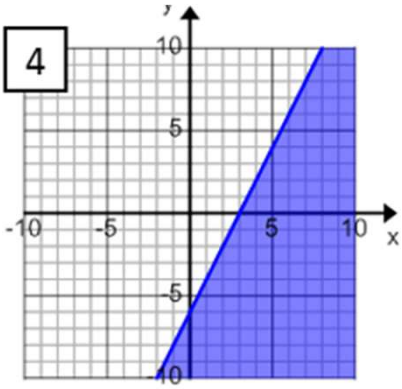

c) $2x < y + 6$

Graph 3

d) $2x - 6 \leq y$

Graph 1