Graphs of Linear Inequalities

Graph the solution set in the coordinate plane.

a)

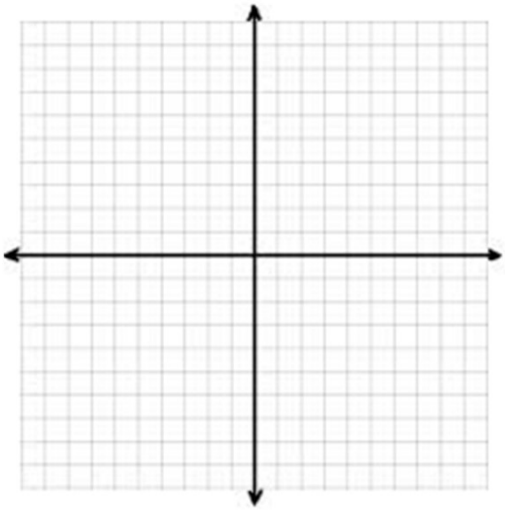

$2x - 8y \leq 24$

b)

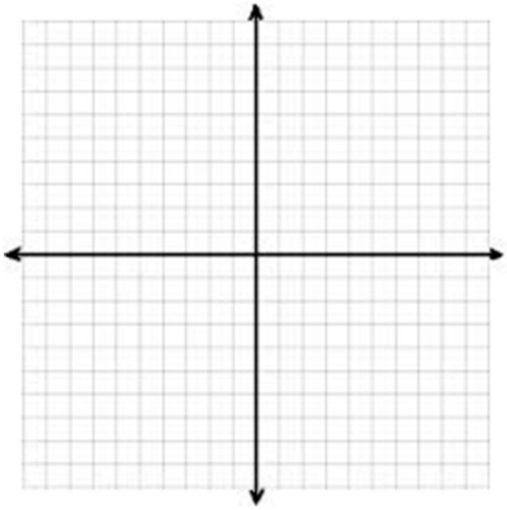

$3x < y$

c)

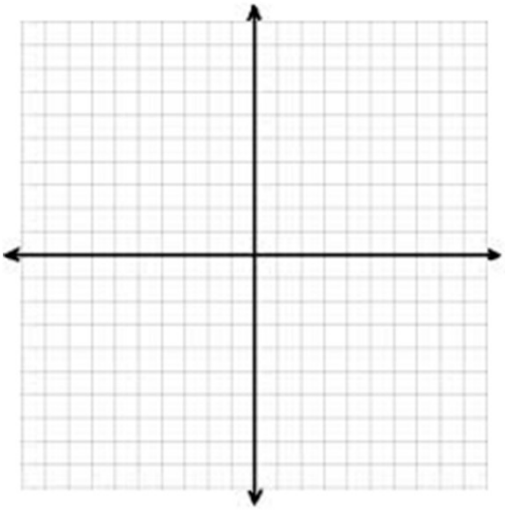

Graphs of Linear Inequalities

$2x > 0$

Graph the solution set in the coordinate plane.

a)

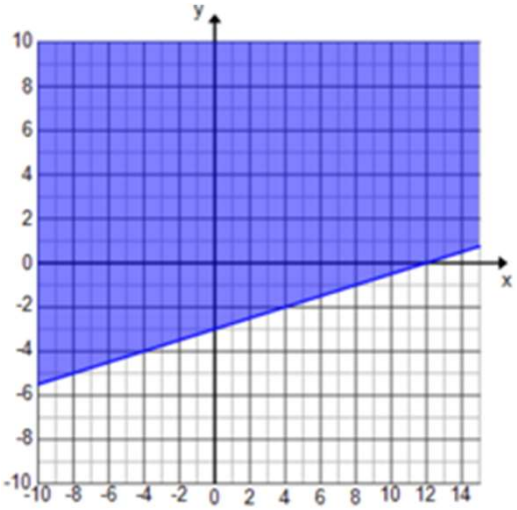

$2x - 8y \leq 24$

b)

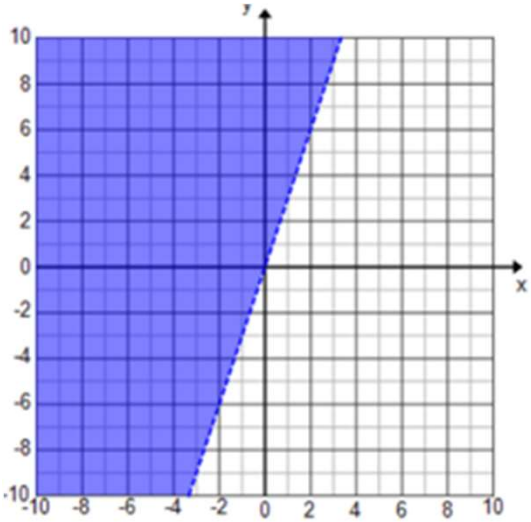

$3x < y$

c)

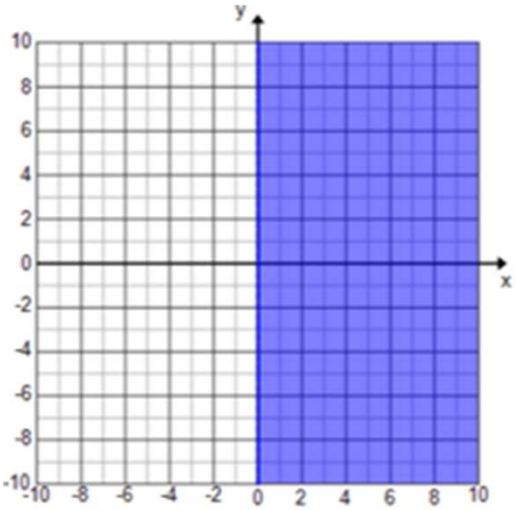

$2x > 0$

Go to onlinemathlearning.com for more free math resources