Graphs of Linear Inequalities

Graph the solution set in the coordinate plane.

a)

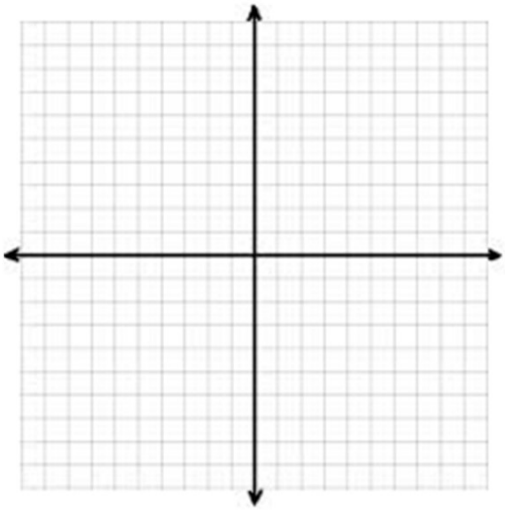

$-10x + y > 25$

b) $-6 \leq y$

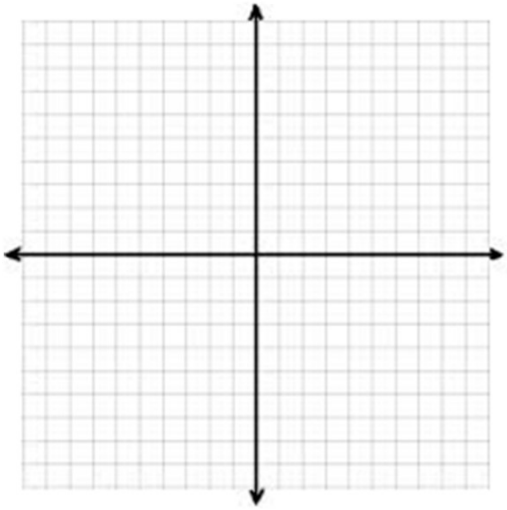

$c)\ y \leq -7.5x + 15$

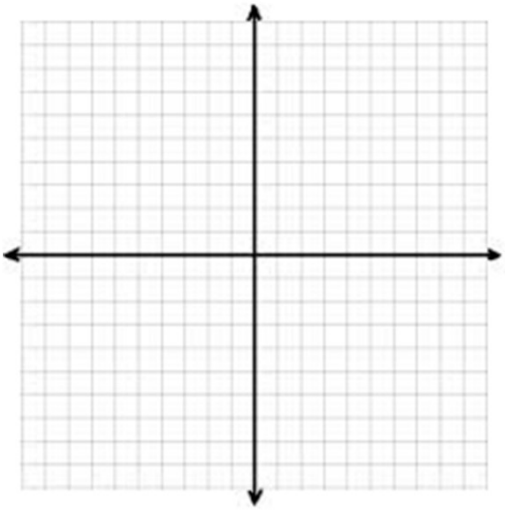

Graphs of Linear Inequalities

Graph the solution set in the coordinate plane.

a)

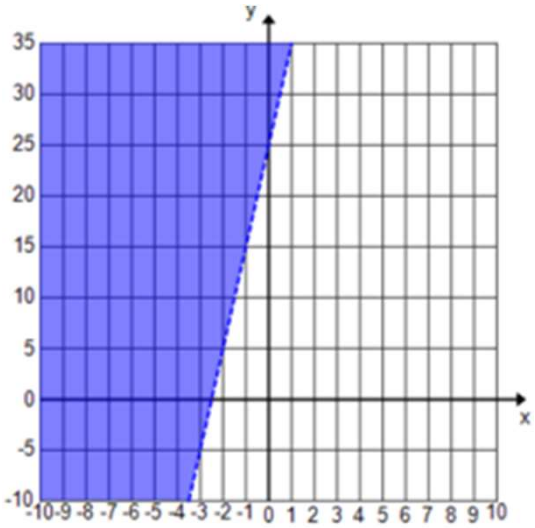

$-10x + y > 25$

b) $-6 \leq y$

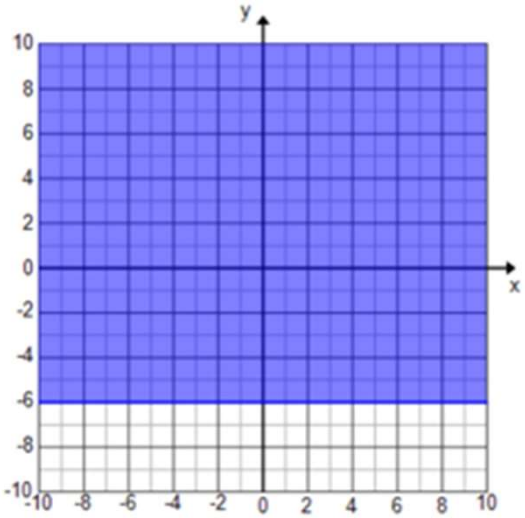

$c)\ y \leq -7.5x + 15$

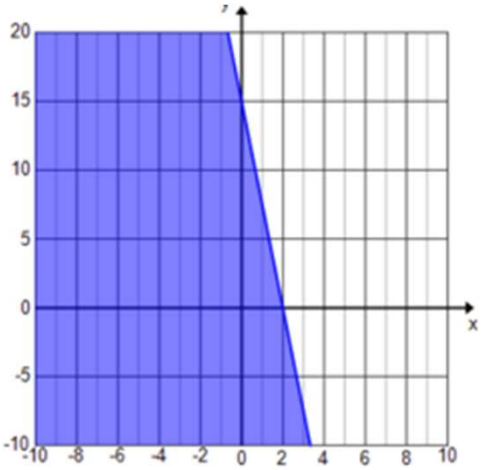

Go to onlinemathlearning.com for more free math resources