Graphs of Linear Equations & Inequalities

Graph the following equations and inequalities:

$a)\ y = x$

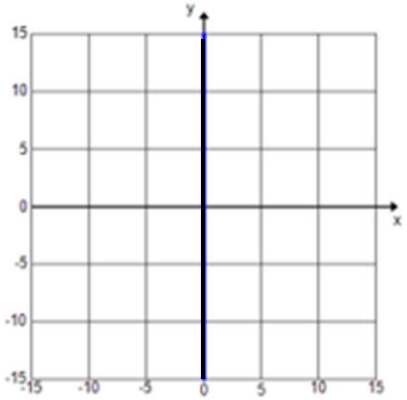

$b)\ y \geq x$

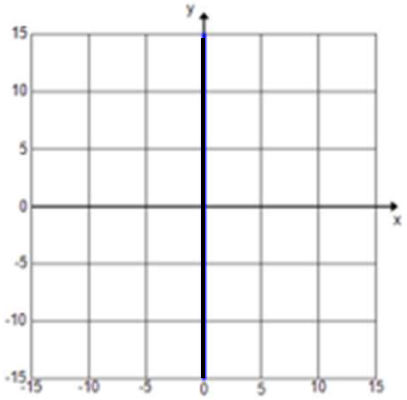

c)

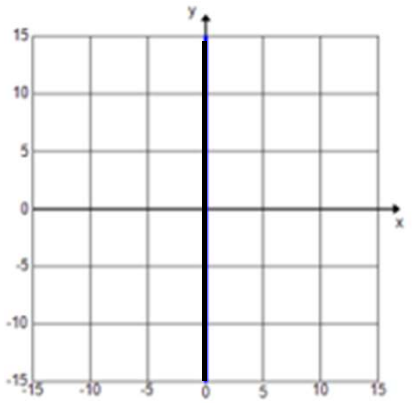

Graphs of Linear Equations & Inequalities

$x \geq y$

Graph the following equations and inequalities:

$a)\ y = x$

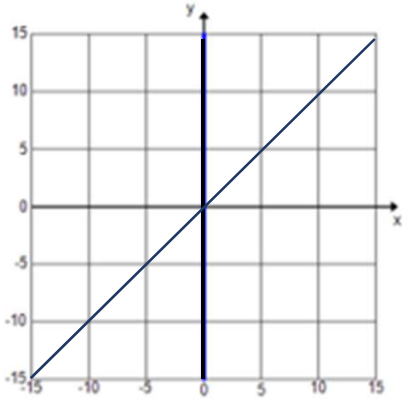

$b)\ y \geq x$

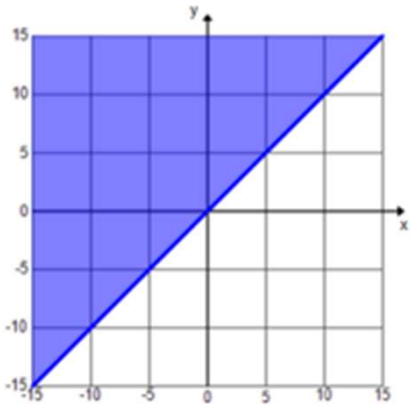

c)

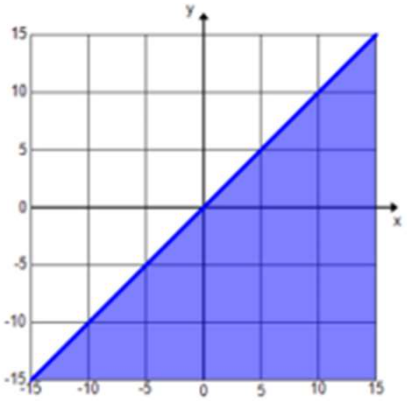

$x \geq y$

Go to onlinemathlearning.com for more free math resources