Divide Shapes Worksheets

1.

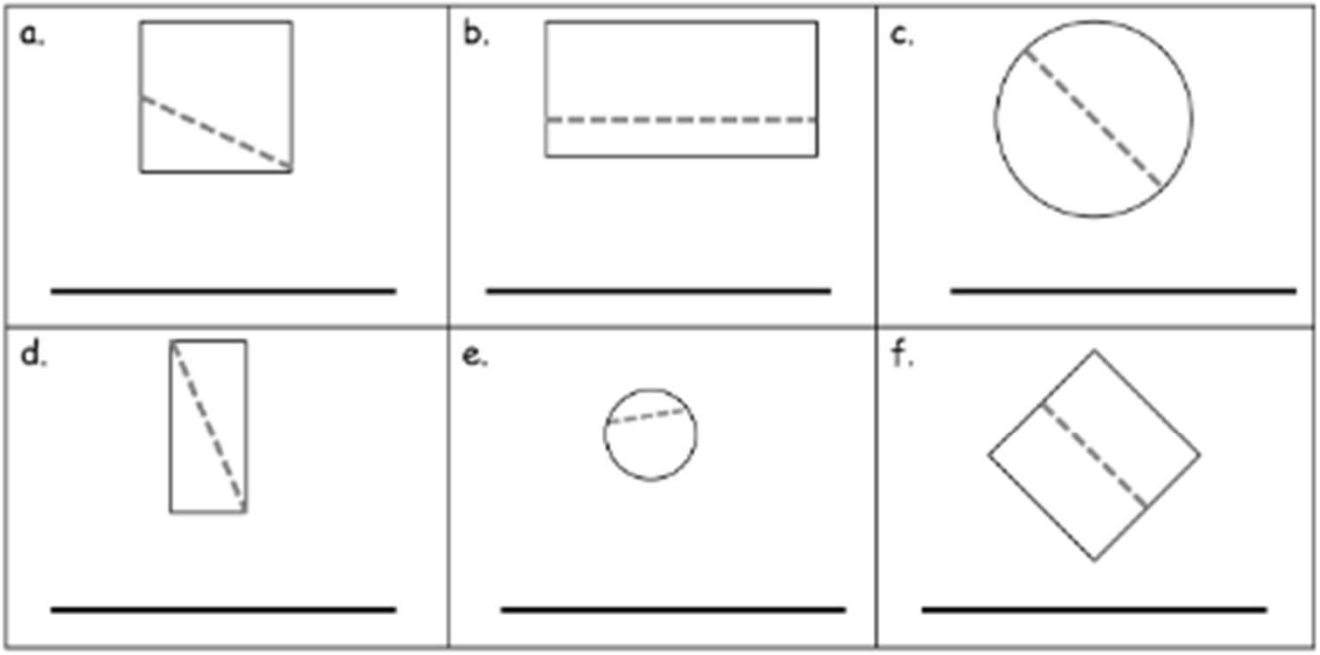

Are the shapes divided into halves? Write yes or no.

2.

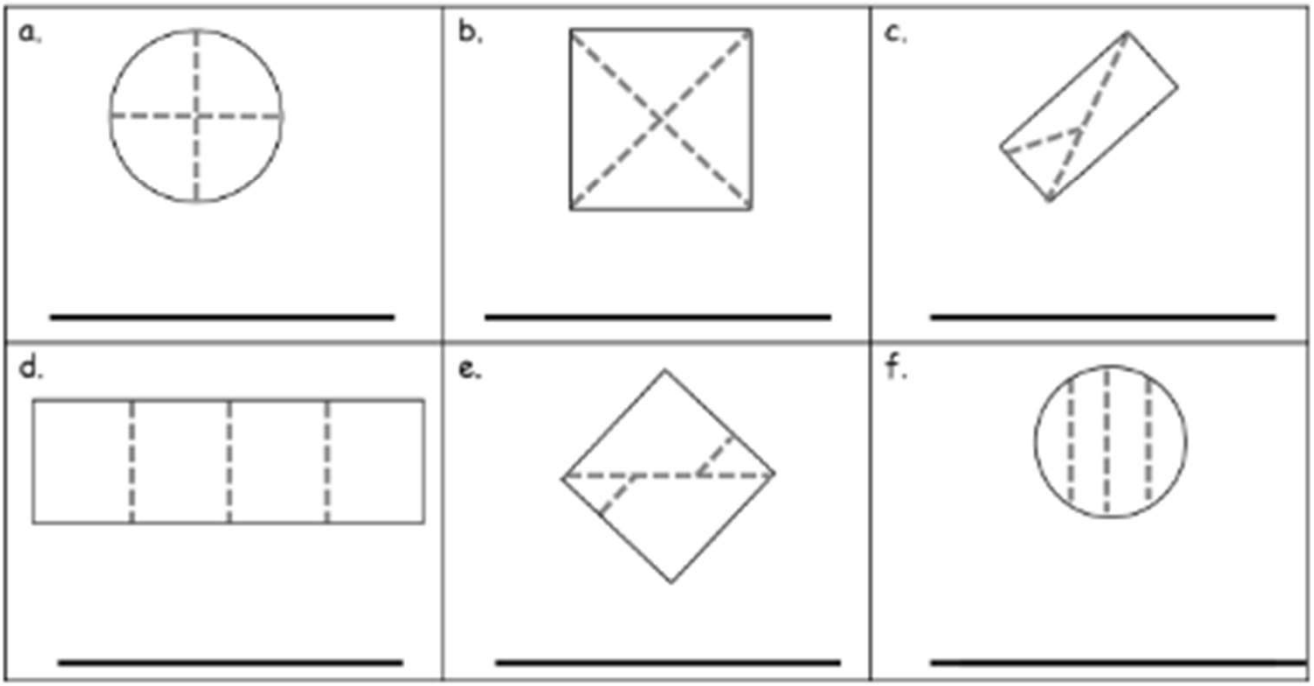

Are the shapes divided into quarters? Write yes or no.

Go to onlinemathlearning.com for more free math resources

Divide Shapes Worksheets

3. Color half of each shape.

a.

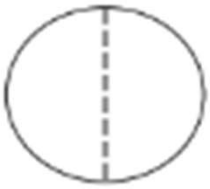

b.

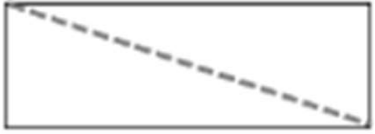

c.

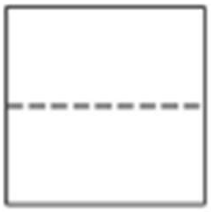

d.

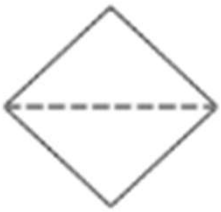

e.

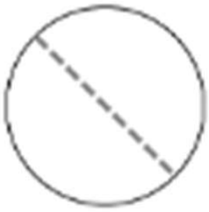

f.

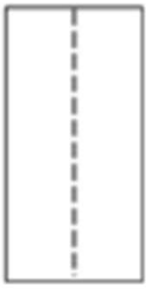

4. Color 1 fourth of each shape.

a.

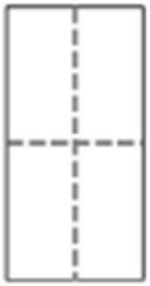

b.

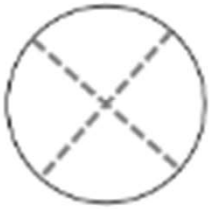

c.

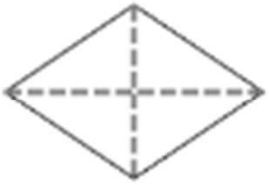

d.

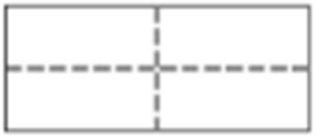

e.

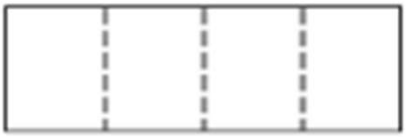

Divide Shapes Worksheets

1.

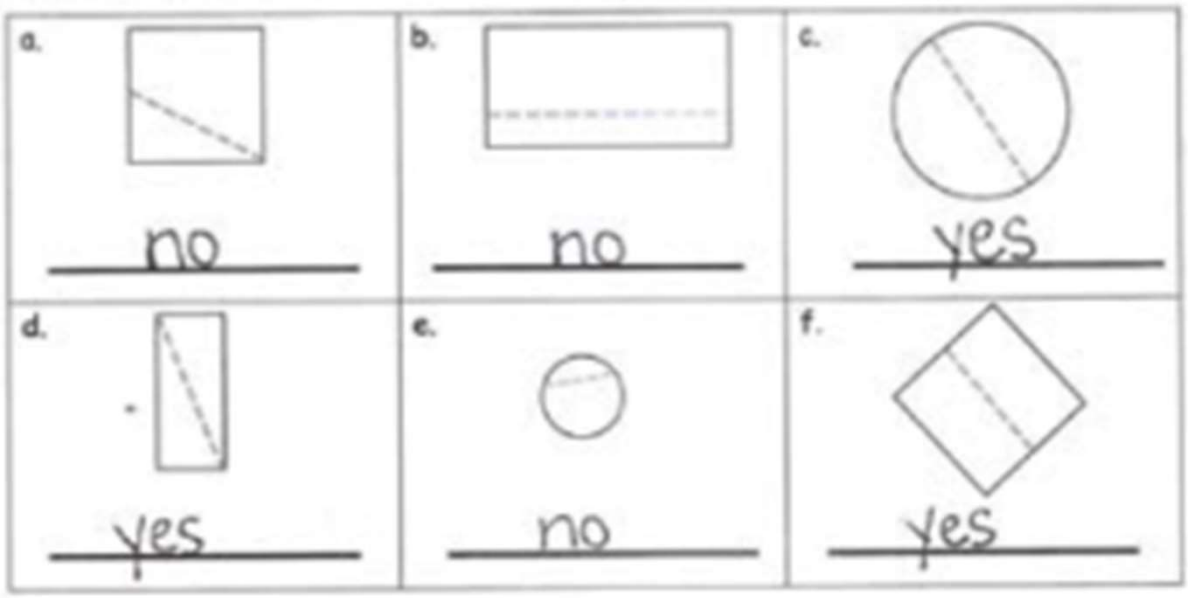

Are the shapes divided into halves? Write yes or no.

2.

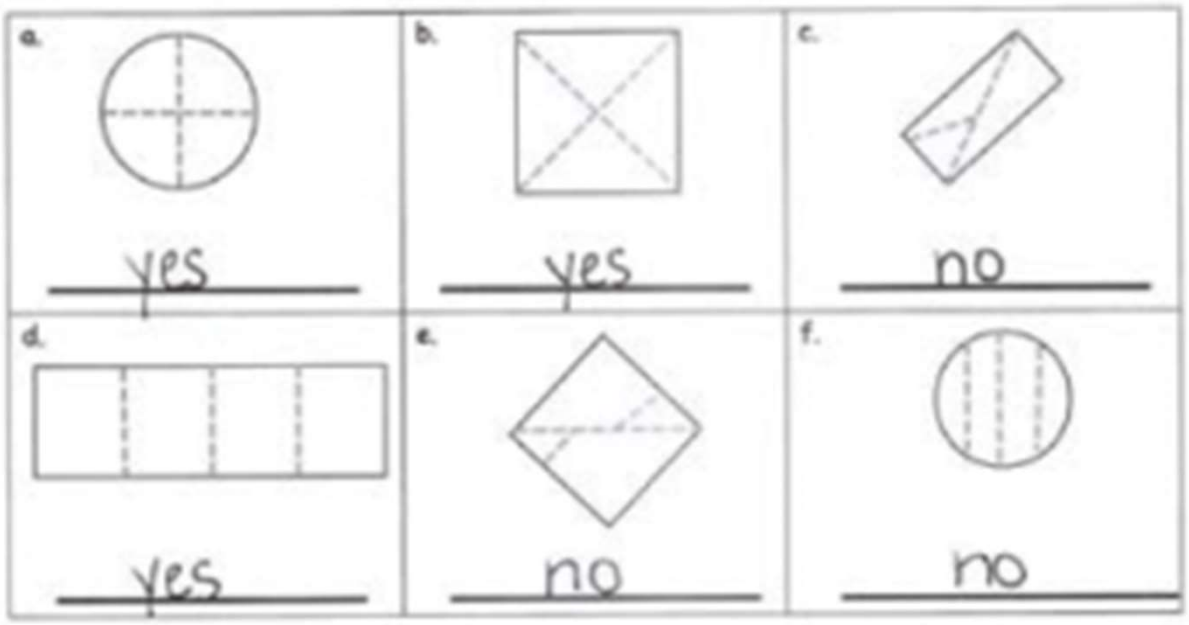

Are the shapes divided into quarters? Write yes or no.

Divide Shapes Worksheets

3.

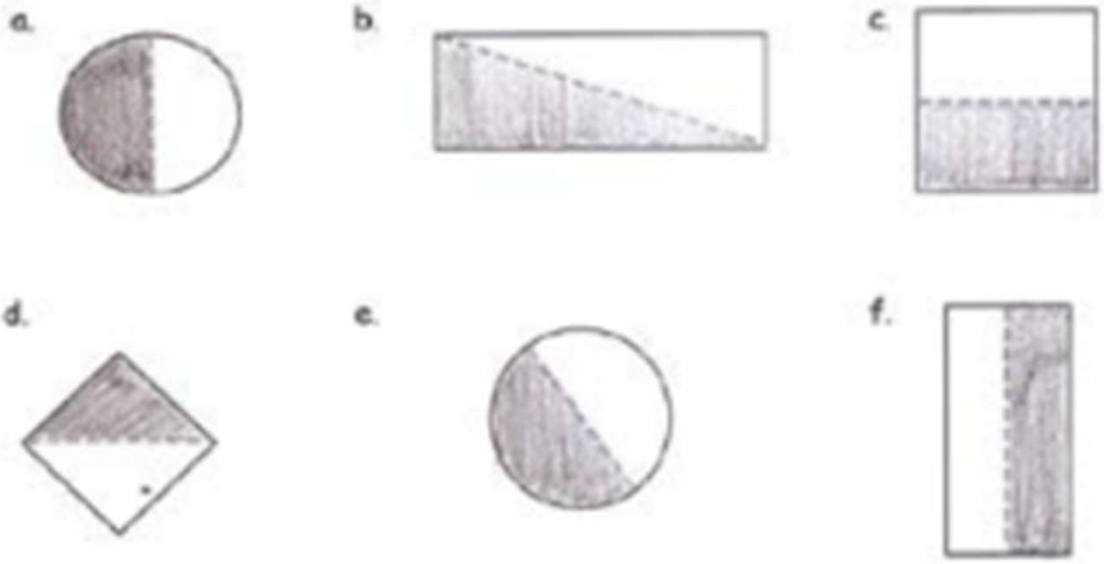

Color half of each shape.

4.

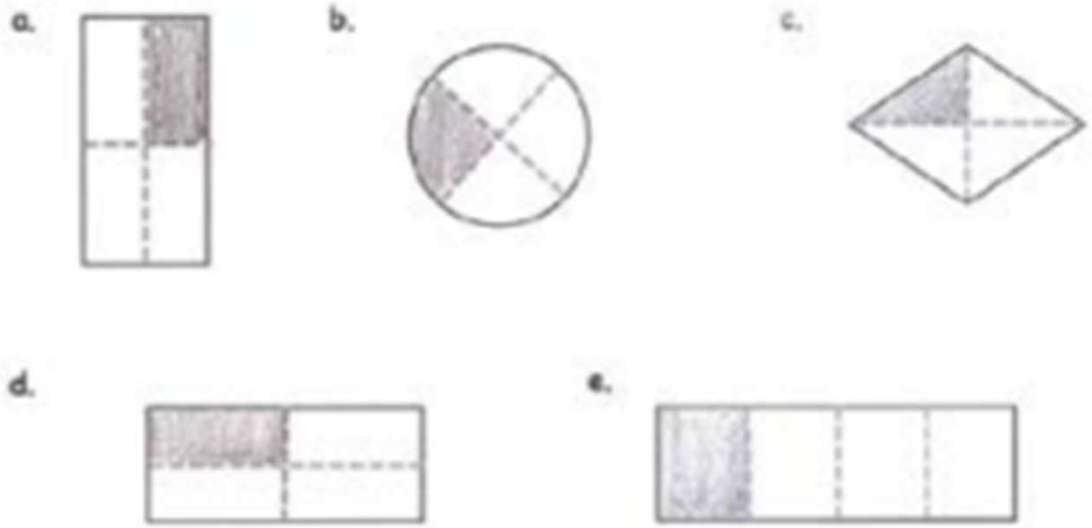

Color 1 fourth of each shape.