Cube Worksheets

1.

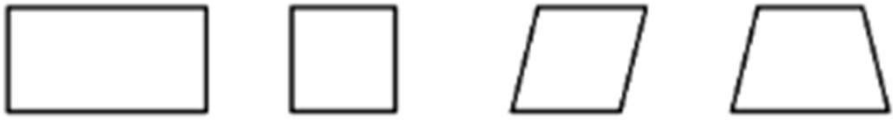

Circle the shape that could be the face of a cube.

2. What is the most precise name of the shape you circled? _____

3. How many faces does a cube have? _____

4. How many edges does a cube have? _____

5. How many corners does a cube have? _____

6.

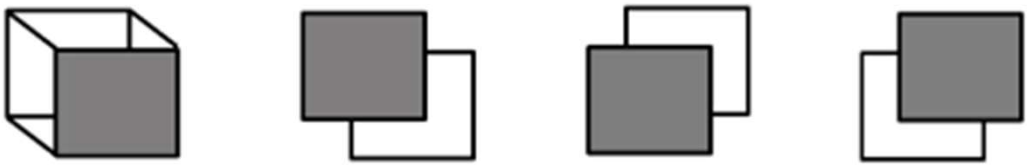

Connect the corners of the squares to make a different kind of drawing of a cube.
The first one is done for you.

7.

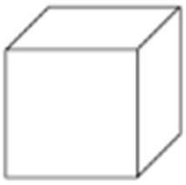

Derrick looked at the cube below. He said that a cube only has 3 faces.
Explain why Derrick is incorrect.

_____

_____

_____

Cube Worksheets

1.

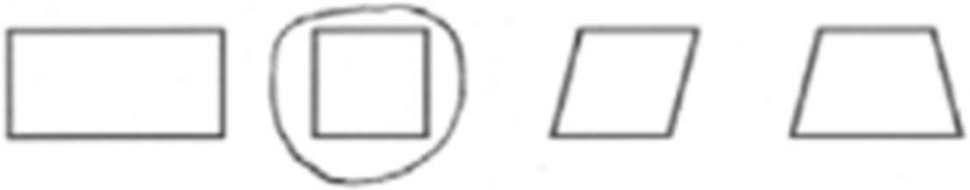

Circle the shape that could be the face of a cube.

2. What is the most precise name of the shape you circled? square
3. How many faces does a cube have? 6
4. How many edges does a cube have? 12
5. How many corners does a cube have? 8

6.

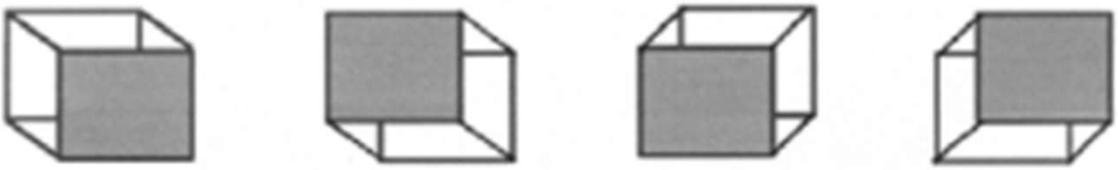

Connect the corners of the squares to make a different kind of drawing of a cube. The first one is done for you.

7.

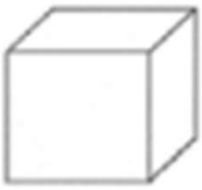

Derrick looked at the cube below. He said that a cube only has 3 faces. Explain why Derrick is incorrect.

Derrick only counted the 3 faces he can see but there are 3 more faces of the cube he can not see.