
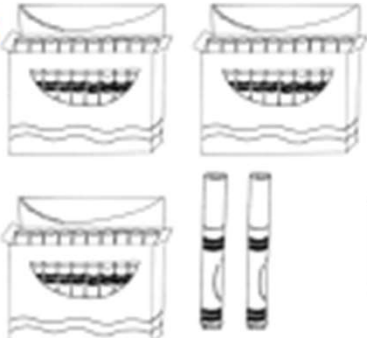
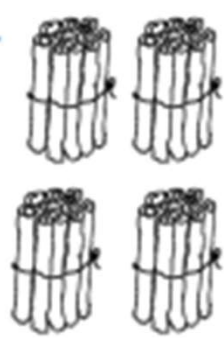
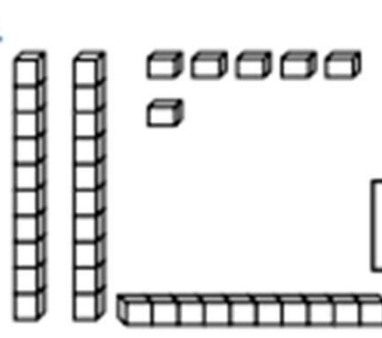



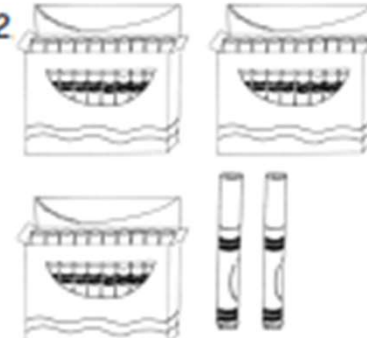
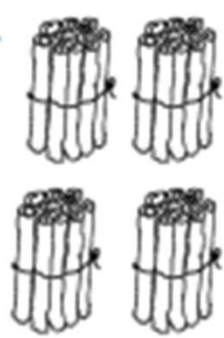
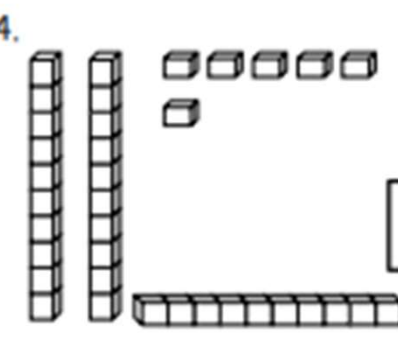
Counting Tens and Ones Worksheets

Complete the number bonds.

<p>1.</p>  <p>A number bond with a top box and two bottom boxes.</p>	<p>2.</p>  <p>A number bond with a top box and two bottom boxes.</p>
<p>3.</p>  <p>A number bond with a top box and two bottom boxes.</p>	<p>4.</p>  <p>A number bond with a top box and two bottom boxes.</p>

Counting Tens and Ones Worksheets

Complete the number bonds.

<p>1.</p>  <p>28</p> <p>20 8</p>	<p>2.</p>  <p>32</p> <p>30 2</p>
<p>3.</p>  <p>40</p> <p>40 0</p>	<p>4.</p>  <p>36</p> <p>30 6</p>