Counting Tens and Ones Worksheets

Circle groups of 10. Write the number.

1.

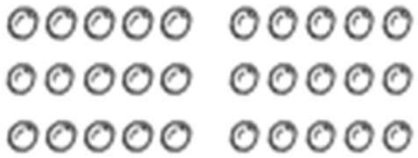

There are _____ grapes.

2.

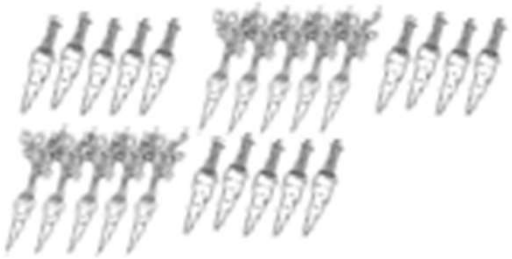

There are _____ carrots.

3.

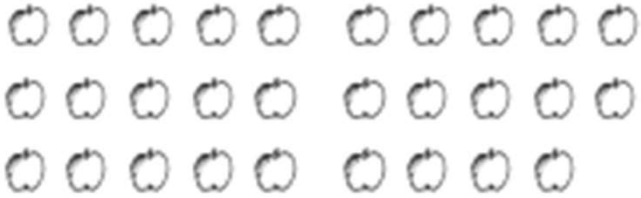

There are _____ apples.

4.

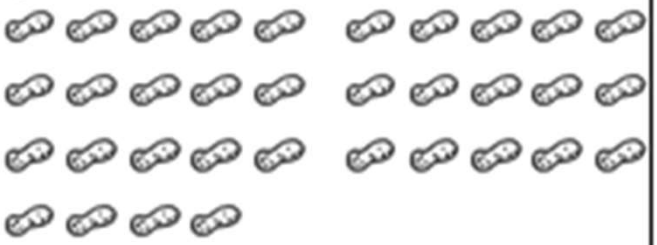

There are _____ peanuts.

5.

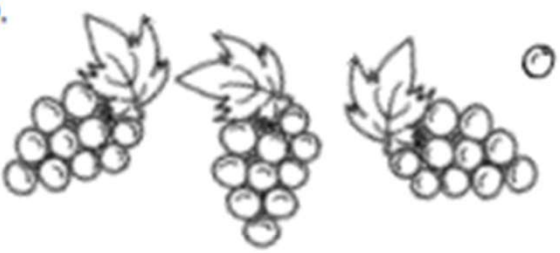

There are _____ grapes.

6.

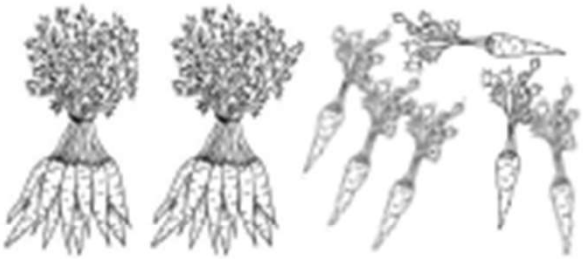

There are _____ carrots.

7.

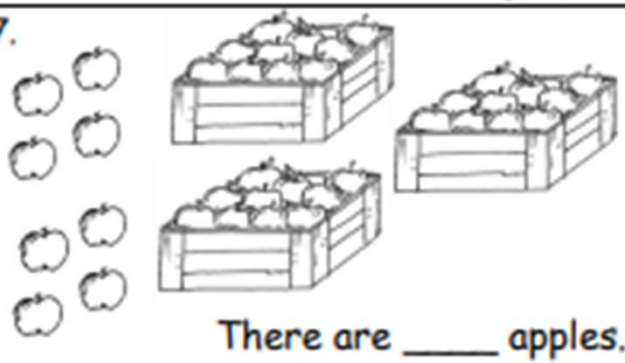

There are _____ apples.

8.

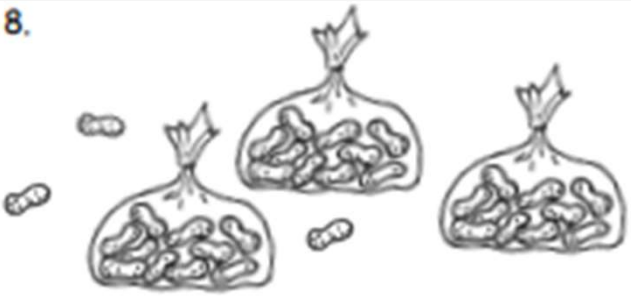

There are _____ peanuts.

Counting Tens and Ones Worksheets

Make a number bond to show tens and ones.

9.

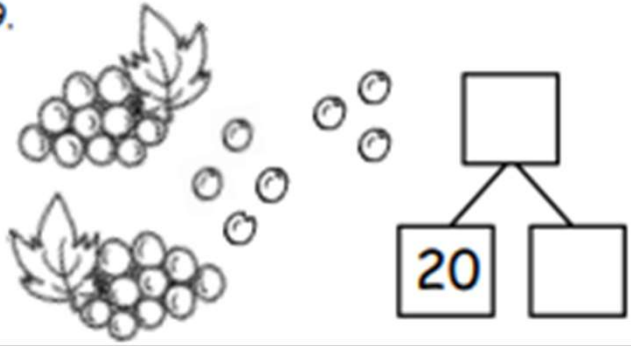

10.

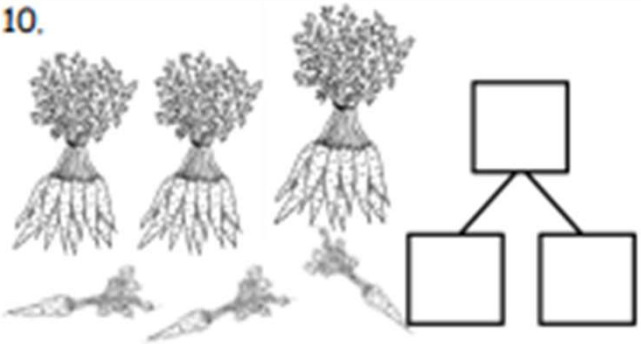

11.

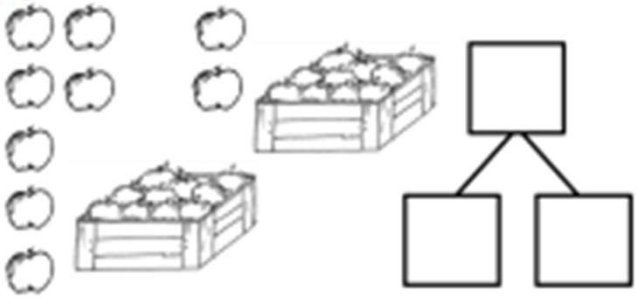

12.

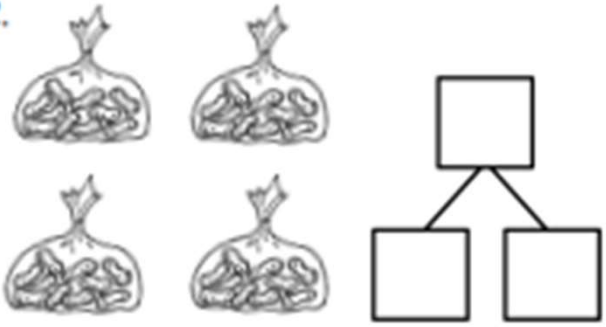

Make a number bond to show tens and ones. Circle tens to help.

13.

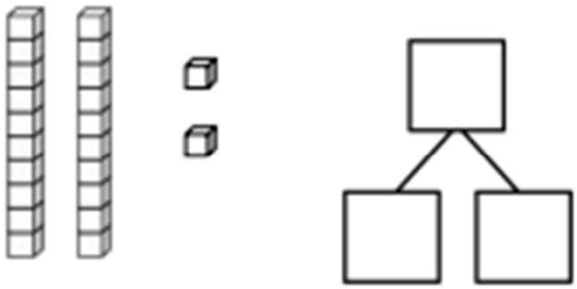

14.

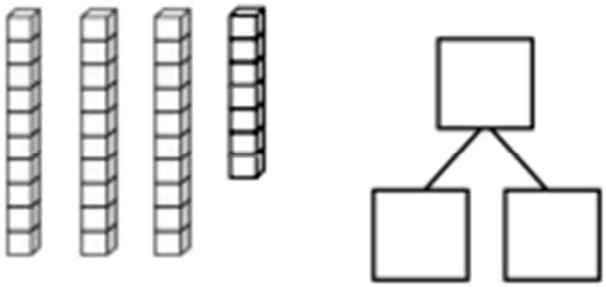

15.

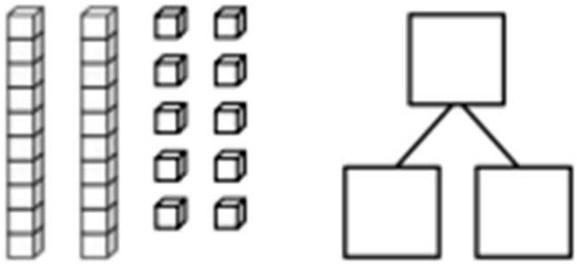

16.

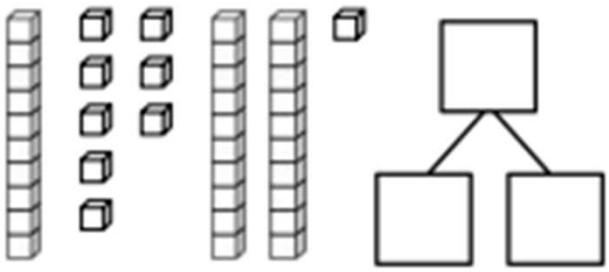

Go to onlinemathlearning.com for more free math resources

Counting Tens and Ones Worksheets

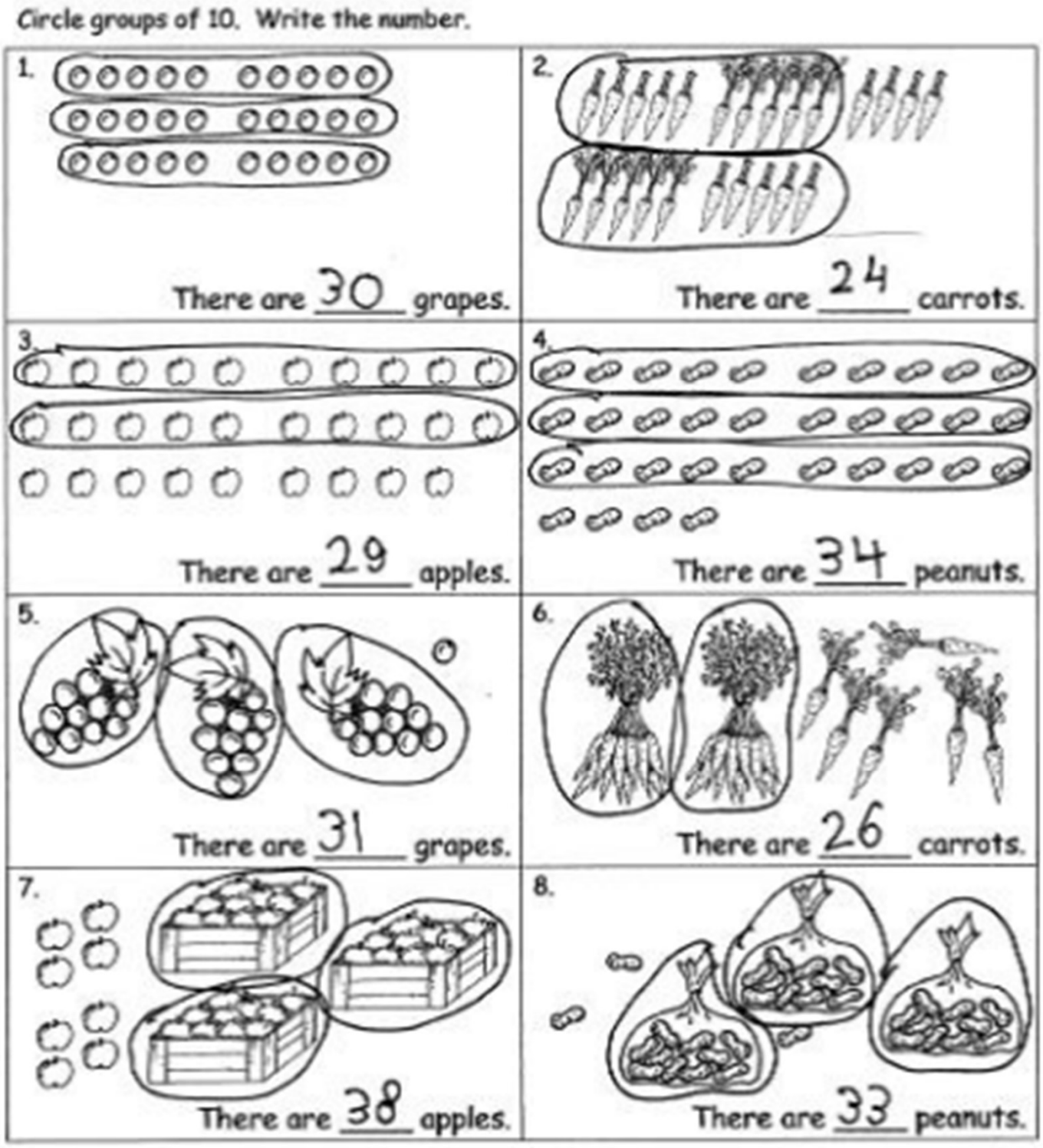

Counting Tens and Ones Worksheets

Make a number bond.

9.

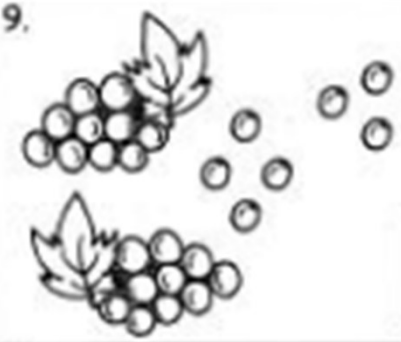

27

20 7

10.

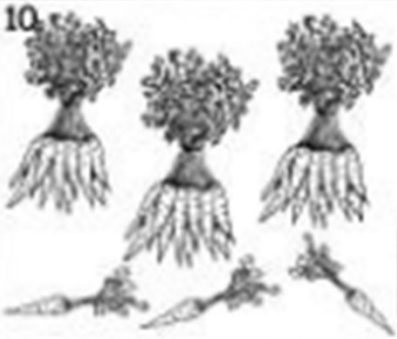

33

30 3

11.

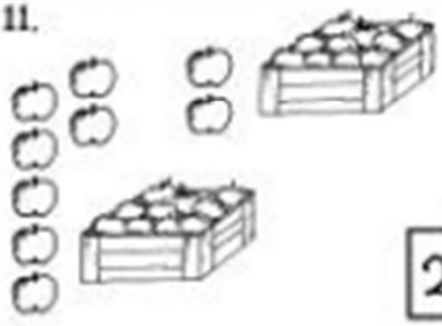

29

20 9

12.

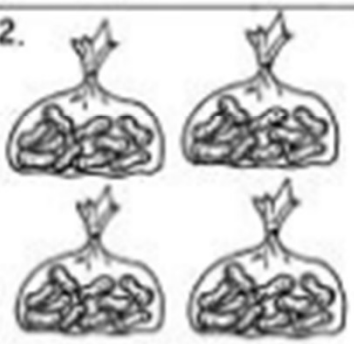

40

40 0

Make a number bond. Circle tens to help.

13.

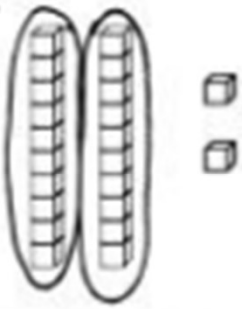

22

20 2

14.

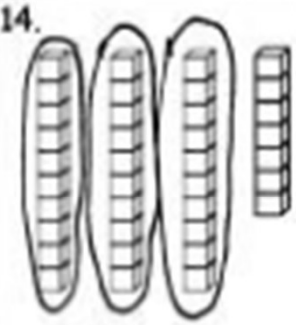

37

30 7

15.

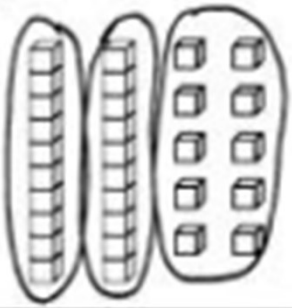

30

30 0

16.

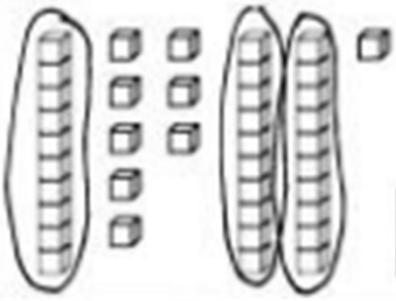

39

30 9