Coin Worksheets (1st Grade)
Pennies, Nickels, Dimes, Quarters

Name _____ Date _____

1. Add pennies to show the written amount.

a.	8 cents	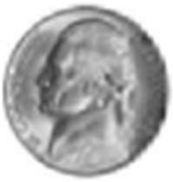
b.	30 cents	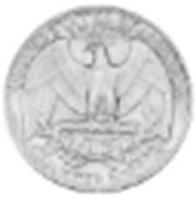
c.	10 cents	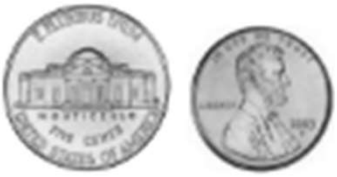
d.	18 cents	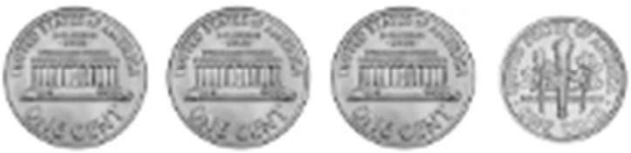

2. Write the value of each group of coins.

a. 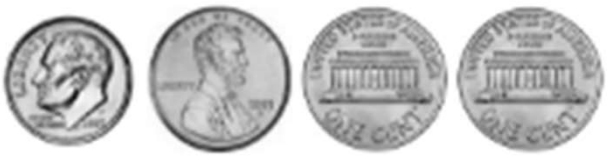 _____ cents

Coin Worksheets (1st Grade)
Pennies, Nickels, Dimes, Quarters

b.

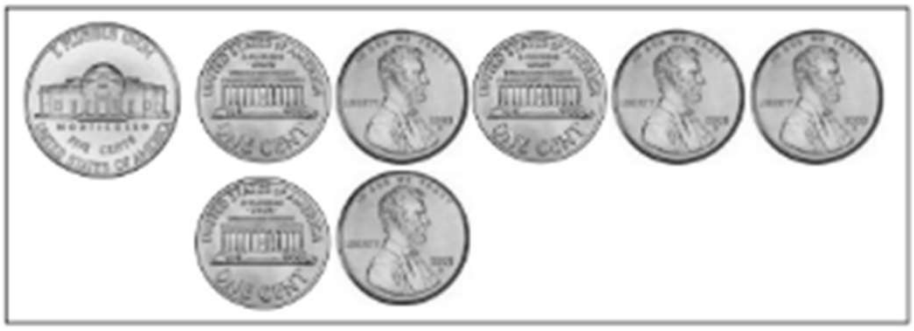

_____ cents

c.

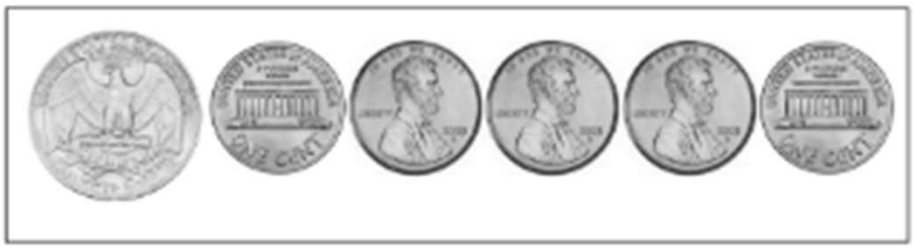

_____ cents

d.

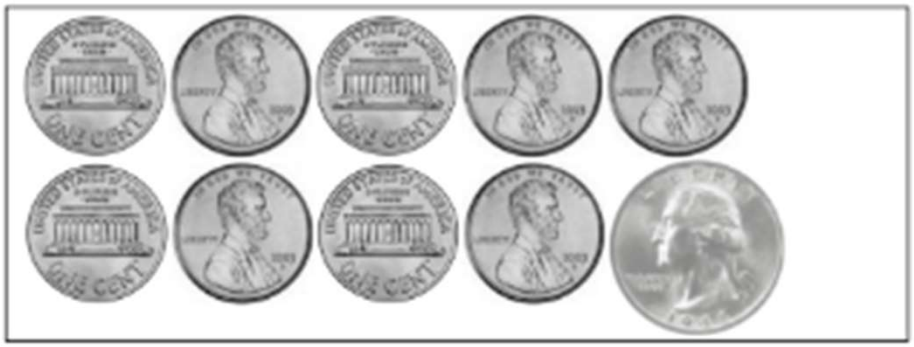

_____ cents

e.

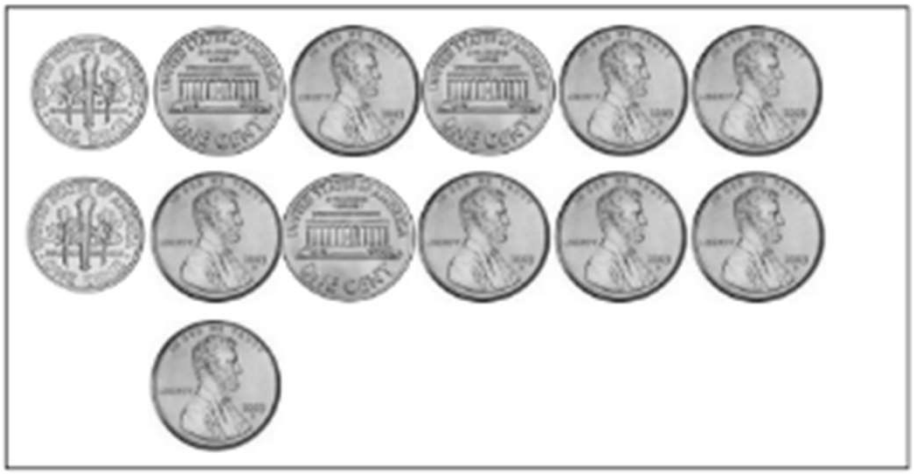

_____ cents

Coin Worksheets (1st Grade)
Pennies, Nickels, Dimes, Quarters

1. Add pennies to show the written amount.

a.	8 cents	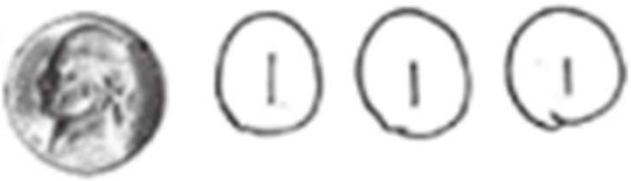
b.	30 cents	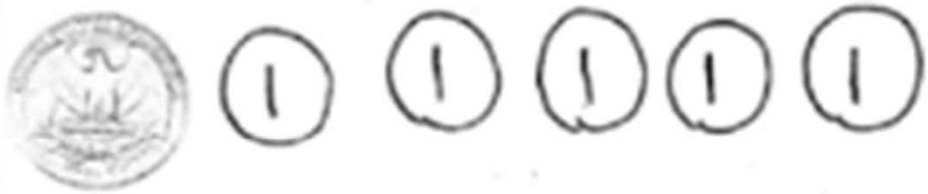
c.	10 cents	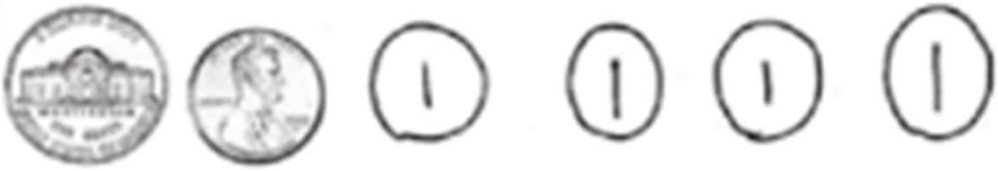
d.	18 cents	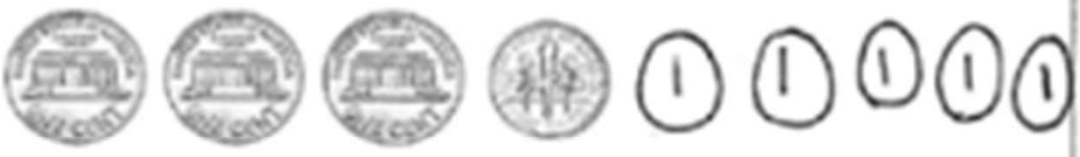

2. Write the value of each group of coins.

a. 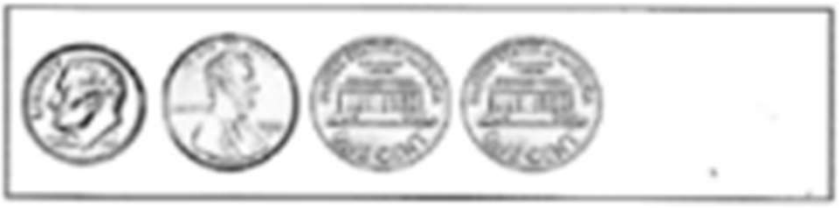

13 cents

Coin Worksheets (1st Grade)
Pennies, Nickels, Dimes, Quarters

b)

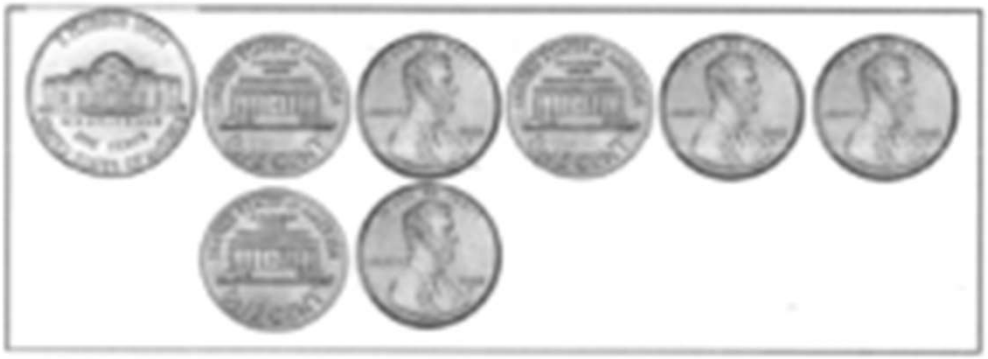

12 cents

c)

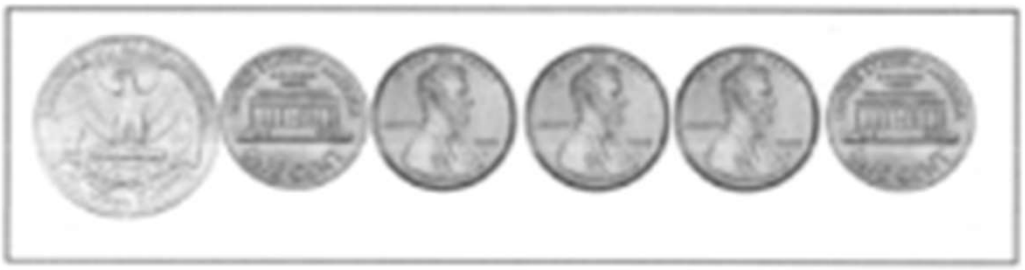

30 cents

d)

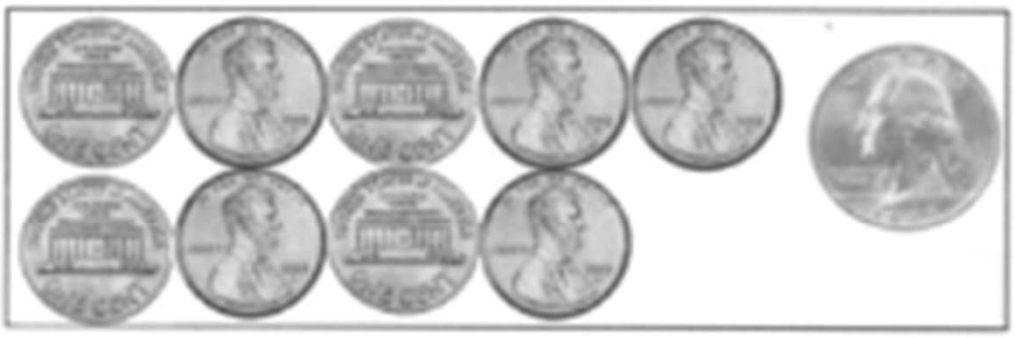

34 cents

e)

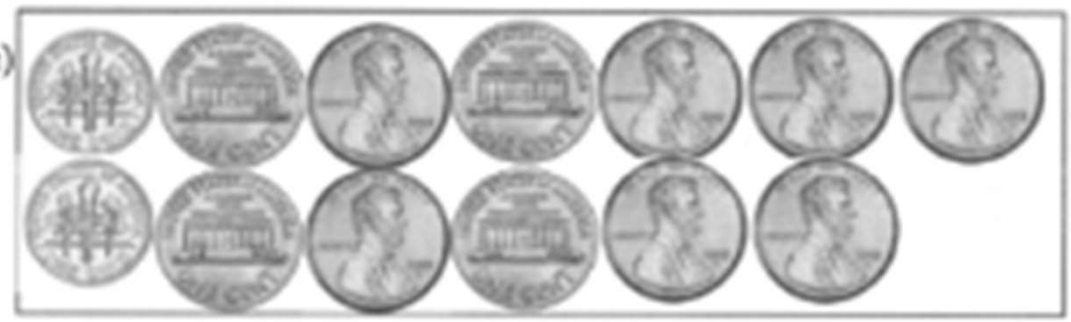

31 cents