Complementary Angles Worksheets

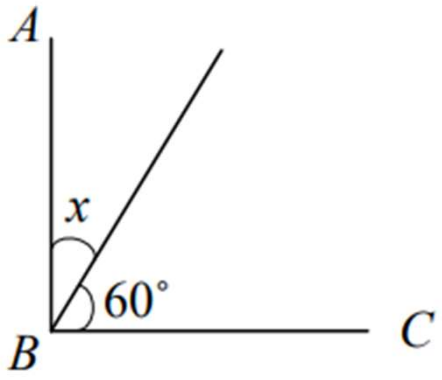

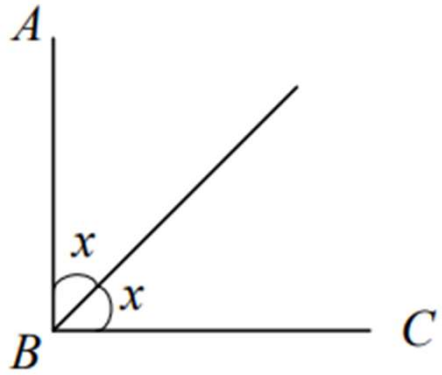

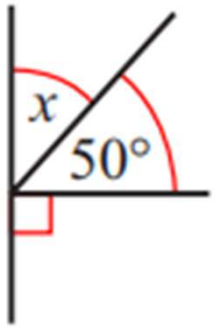

Given that ∠ABC is a right angle, find the value of x for the following figures:

Complementary Angles Worksheets

Given that ∠ABC is a right angle, find the value of x for the following figures:

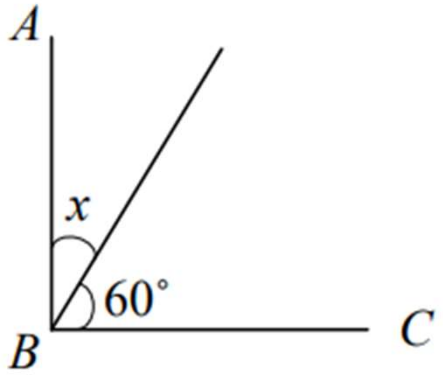

$x = 30^\circ$

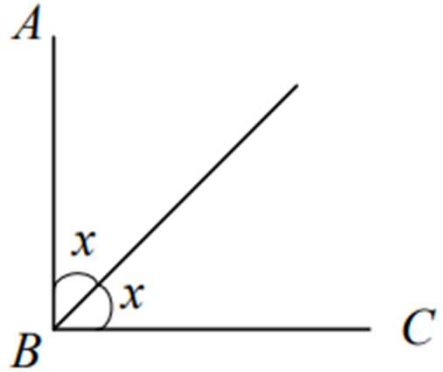

$x = 45^\circ$

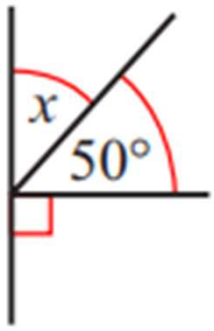

$x = 40^\circ$