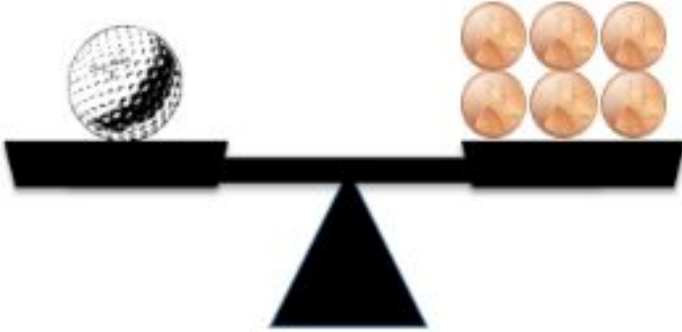



Compare Weights



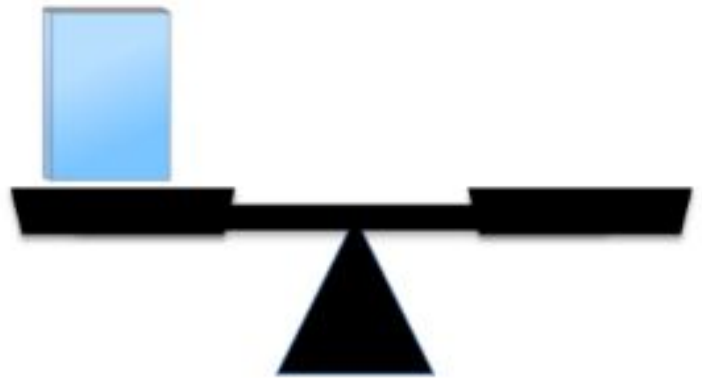
The golf ball is as heavy as _____ pennies.



The toy train is as heavy as _____ pennies.



Draw in the pennies so the carrot is as heavy as 5 pennies.



Draw in the pennies so the book is as heavy as 10 pennies.