Coin Worksheets (1st Grade)
Pennies, Nickels, Dimes

Name _____ Date _____

1.

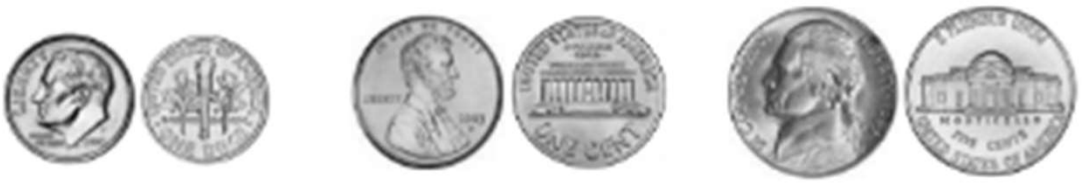

Use the word bank to label the coin. The front and back of the coin is shown.

penny
nickel
dime

a. _____ b. _____ c. _____

2. Draw more pennies to show the value of each coin.

a.

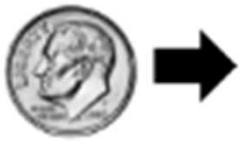

1

b.

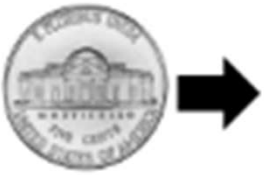

1

3.

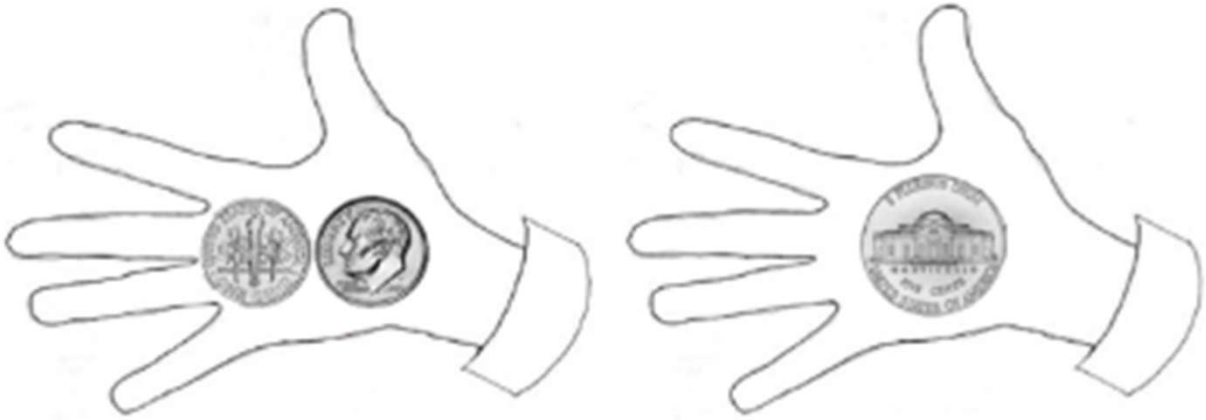

Kim has 5 cents in her hand. Cross off (x) the hand that cannot be Kim's.

Coin Worksheets (1st Grade)
Pennies, Nickels, Dimes

4.

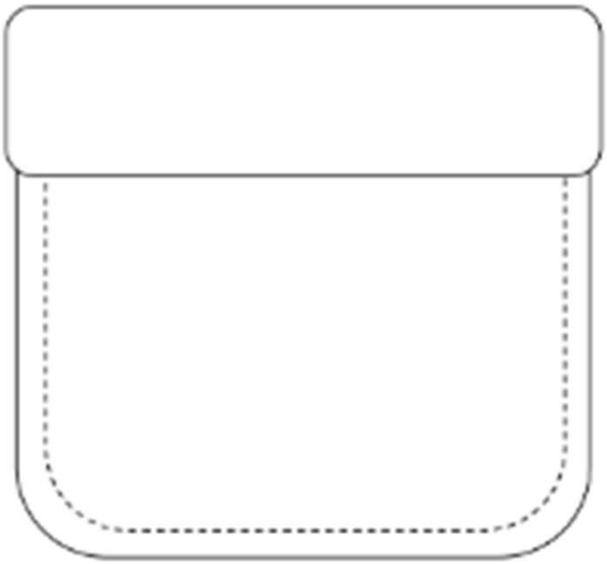

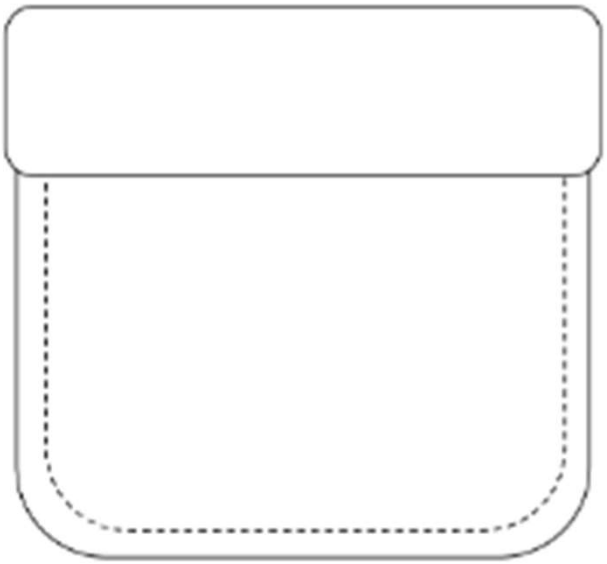

Anton has 10 cents in his pocket. One of his coins is a nickel. Draw coins to show two different ways he could have ten cents with the coins he has in his pocket.

5. Emi says she has more money than Kiana. Is she correct? Why or why not?

Emi's Money

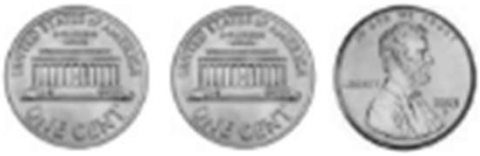

Kiana's Money

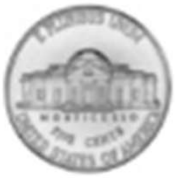

Emi is correct/not correct because _____

_____

Coin Worksheets (1st Grade)
Pennies, Nickels, Dimes

1.

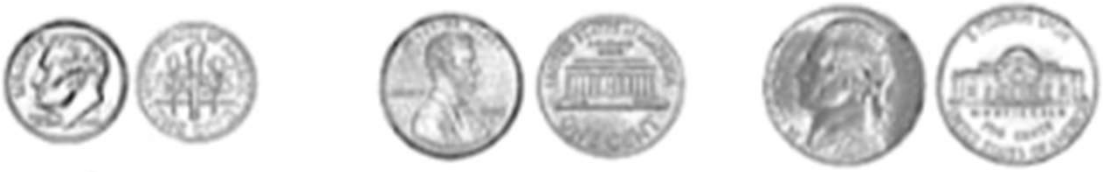

Use the word bank to label the coin. The front and back of the coin is shown.

penny
nickel
dime

a. dime b. penny c. nickel

2. Draw more pennies to show the value of each coin.

a.

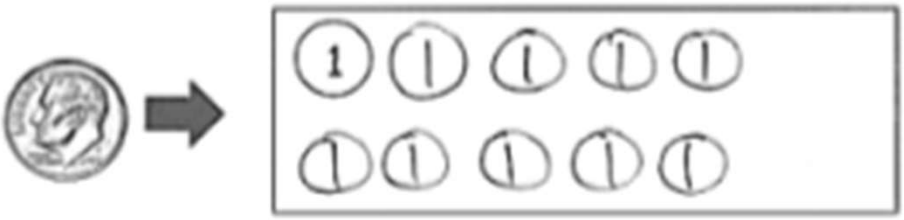

b.

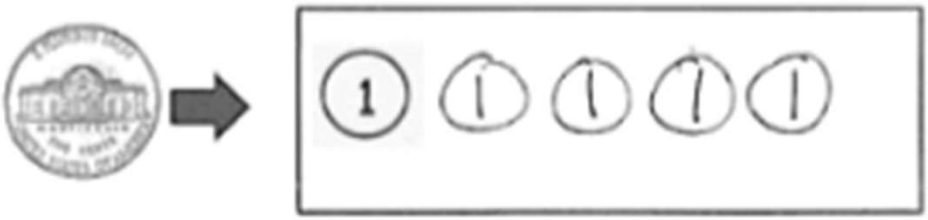

3.

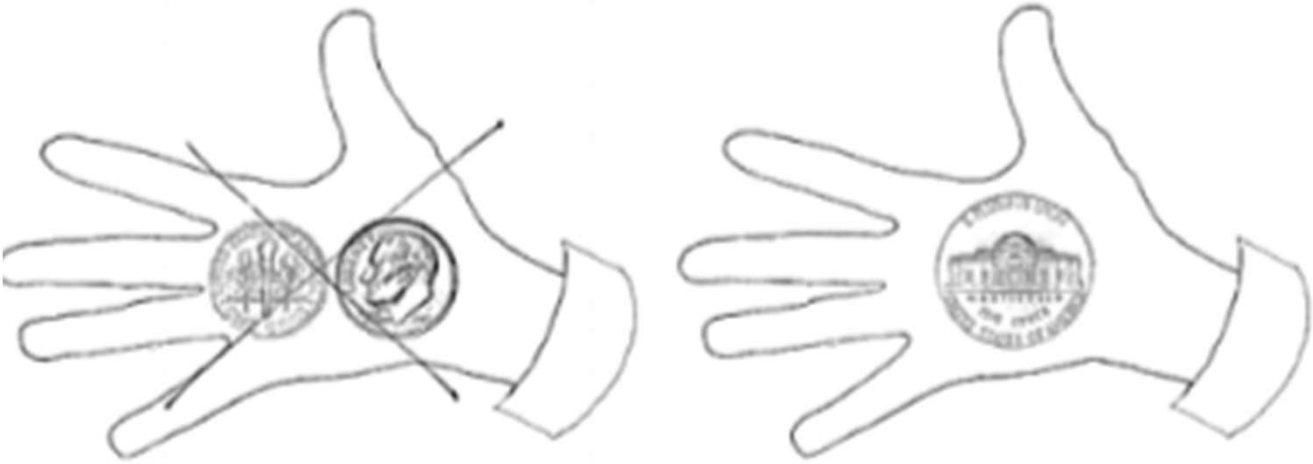

Kim has 5 cents in her hand. Cross off (x) the hand that cannot be Kim's.

Coin Worksheets (1st Grade)
Pennies, Nickels, Dimes

4.

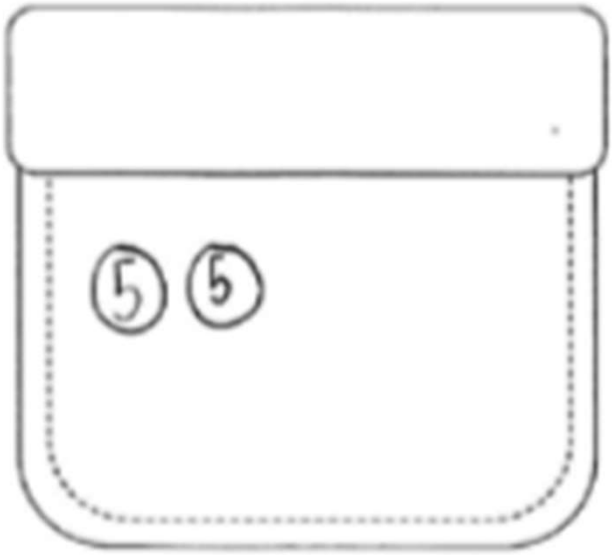

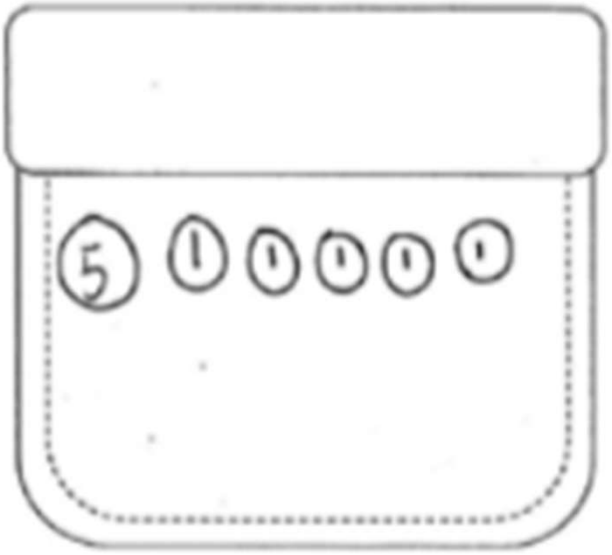

Anton has 10 cents in his pocket. One of his coins is a nickel. Draw coins to show two different ways he could have ten cents with the coins he has in his pocket.

5. Emi says she has more money than Kiana. Is she correct? Why or why not?

Emi's Money

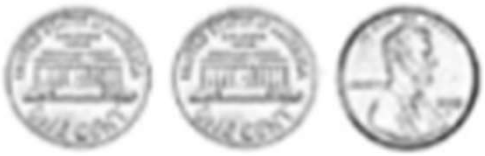

Kiana's Money

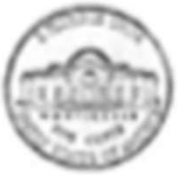

Emi is correct / not correct because she has only 3 cents and Kiana has 5 cents.