Area of Triangle (using Sine) Worksheets

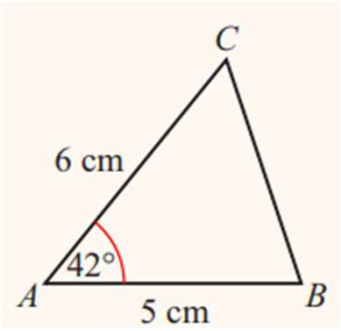

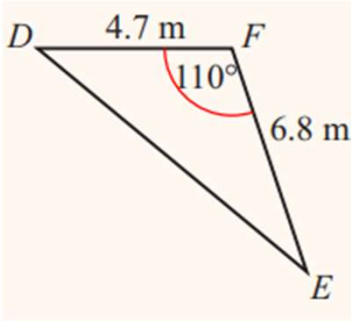

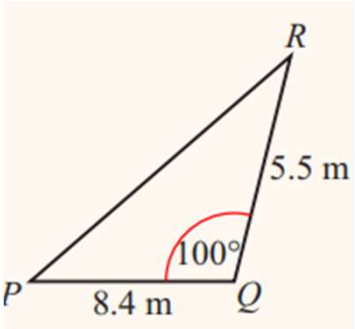

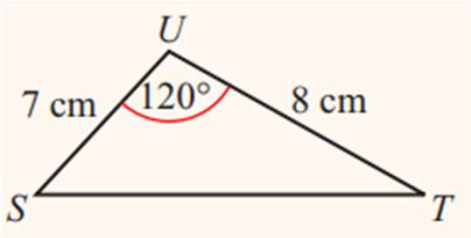

Find the area of the following triangles. Give your answer correct to one decimal place.

Area of Triangle (using Sine) Worksheets

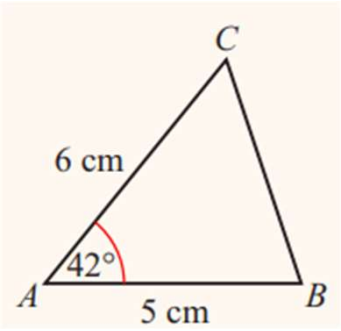

Find the area of the following triangles. Give your answer correct to one decimal place.

10.0 cm^2

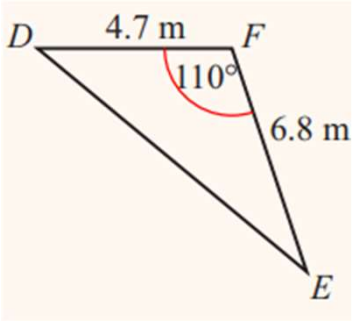

15.0 m^2

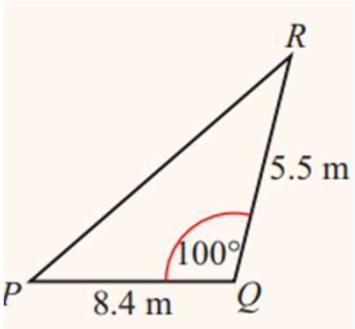

22.7 m^2

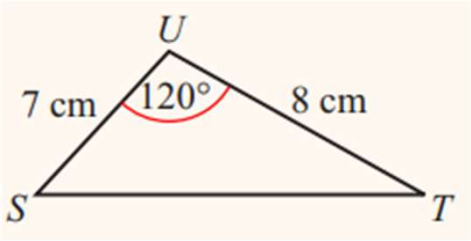

24.2 cm^2