Area of Rectangles

Write a multiplication sentence to find the area of each rectangle.

a.

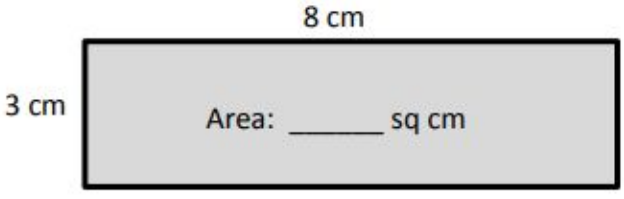

_____ × _____ = _____

b.

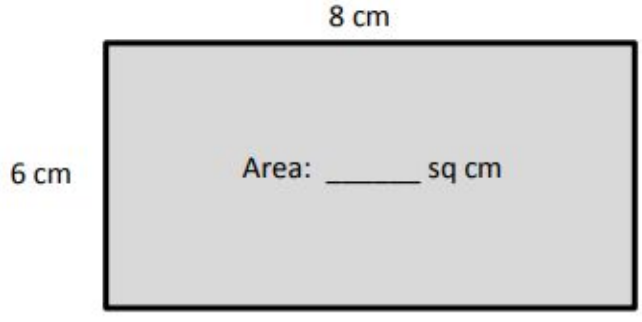

_____ × _____ = _____

c.

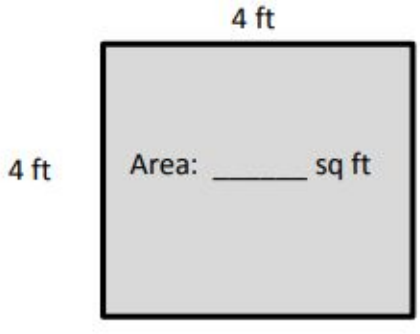

_____ × _____ = _____

d.

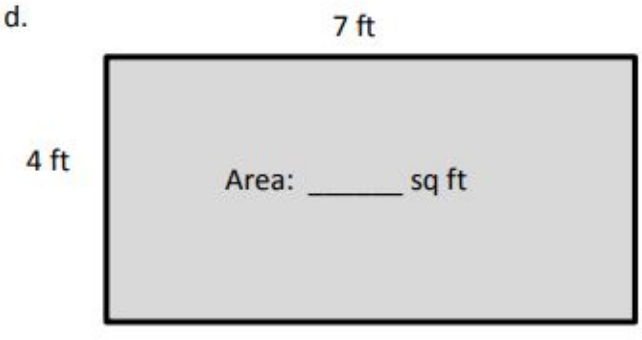

_____ × _____ = _____

Write a multiplication sentence and a division sentence to find the unknown side length for each rectangle.

a.

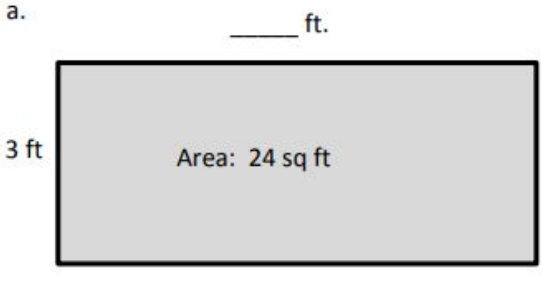

_____ × _____ = _____

_____ ÷ _____ = _____

b.

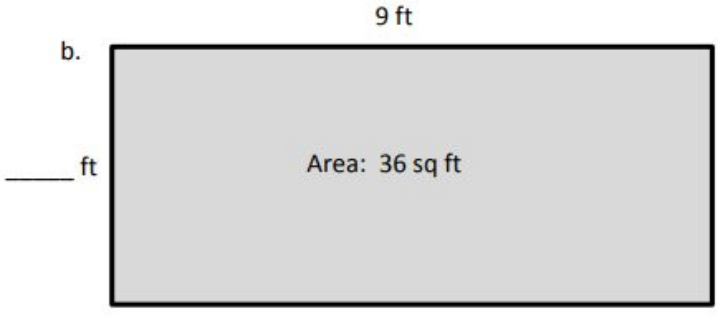

_____ × _____ = _____

_____ ÷ _____ = _____

Go to onlinemathlearning.com for more worksheets

Area of Rectangles

Write a multiplication sentence to find the area of each rectangle.

a.

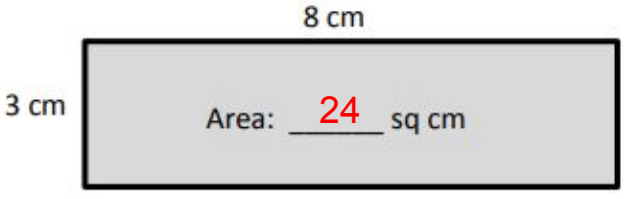

8 × 3 = 24

b.

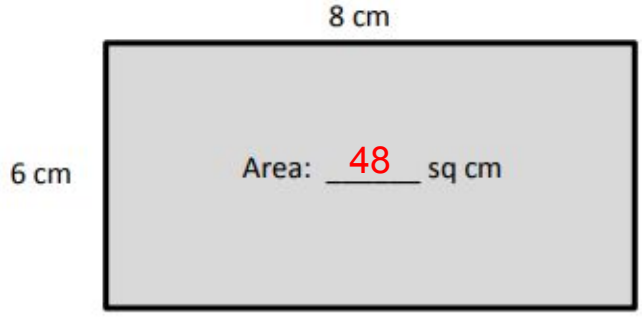

8 × 6 = 48

c.

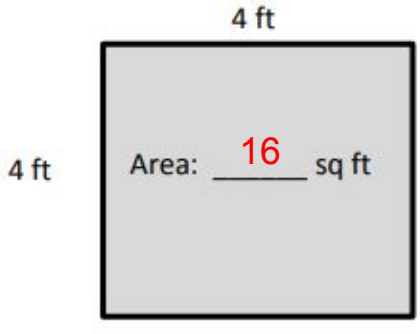

4 × 4 = 16

d.

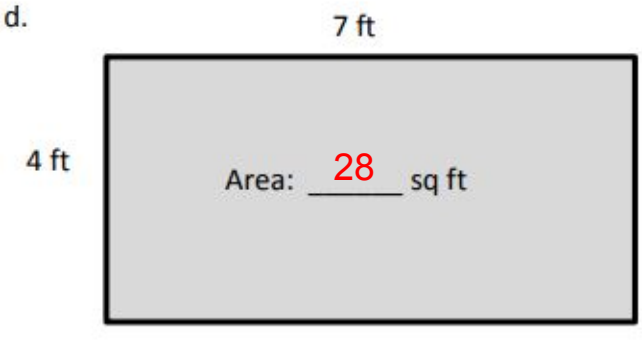

7 × 4 = 28

Write a multiplication sentence and a division sentence to find the unknown side length for each rectangle.

a.

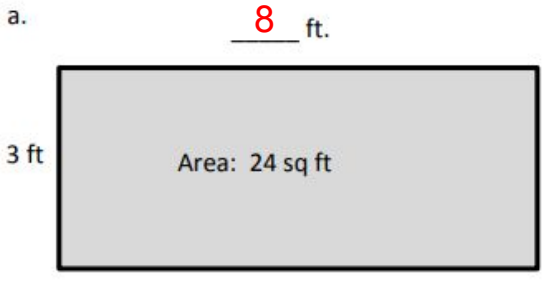

8 × 3 = 24

24 ÷ 3 = 8

b.

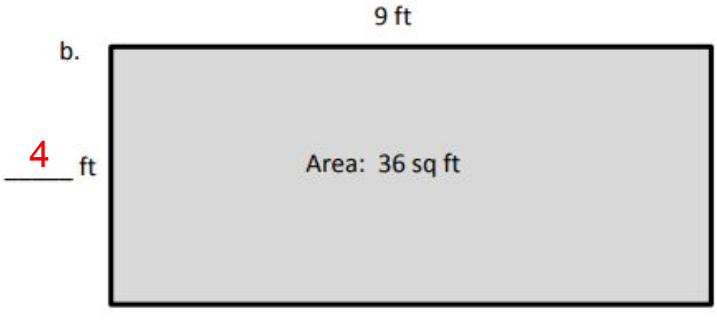

9 × 4 = 36

36 ÷ 9 = 4

Go to onlinemathlearning.com for more worksheets