Area Worksheets (Parallelograms)

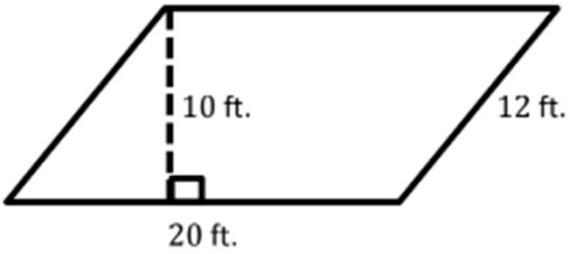

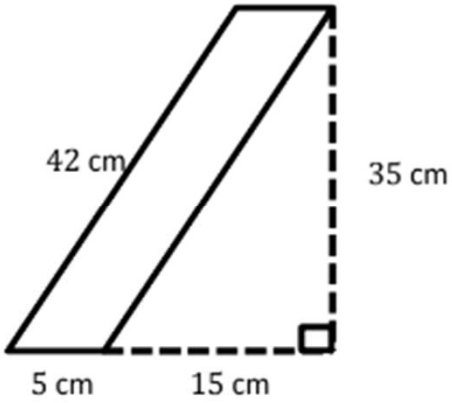

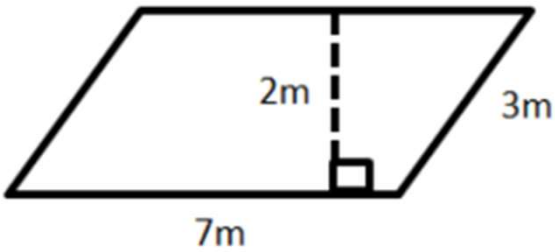

Calculate the area of each parallelogram.

Area Worksheets (Parallelograms)

Calculate the area of each parallelogram.

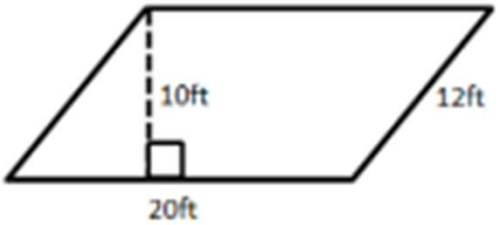

$$A = bh = 20\ ft.(10\ ft.) = 200\ ft^2$$

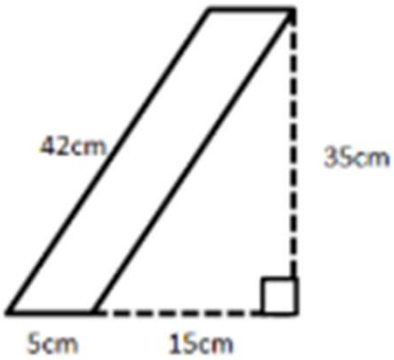

$$A = bh = 5\ cm(35\ cm) = 175\ cm^2$$

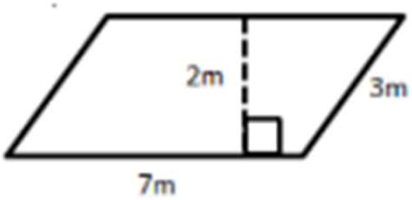

$$A = bh = 7\ m(2\ m) = 14\ m^2$$