Addition Word Problem Worksheets

1. Lee saw 6 squashes and 7 pumpkins growing in his garden. How many vegetables did he see growing in his garden?

Lee saw _____ vegetables.

2. Kiana caught 6 lizards. Her brother caught 6 snakes. How many reptiles do they have altogether?

Kiana and her brother have _____ reptiles.

3. Anton's team has 12 soccer balls on the field and 3 soccer balls in the coach's bag. How many soccer balls does Anton's team have?

Anton's team has _____ soccer balls.

Addition Word Problem Worksheets

4. Emi had 13 friends over for dinner. 4 more friends came over for cake. How many friends came over to Emi's house?

There were _____ friends.

5. 6 adults and 12 children were swimming in the lake. How many people were swimming in the lake?

There were _____ people swimming in the lake.

6. Rose has a vase with 13 flowers. She puts 7 more flowers in the vase. How many flowers are in the vase?

There are _____ flowers in the vase.

Addition Word Problem Worksheets

1.

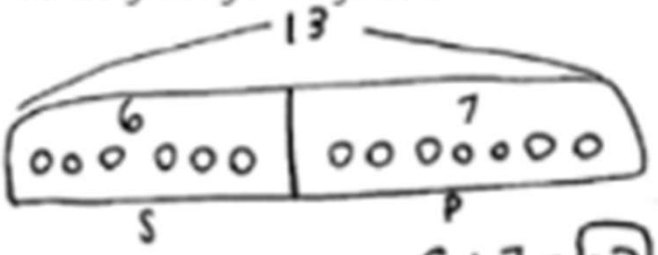

Lee saw 6 squashes and 7 pumpkins growing in his garden. How many vegetables did he see growing in his garden?

$6 + 7 = \boxed{13}$

Lee saw 13 vegetables.

2.

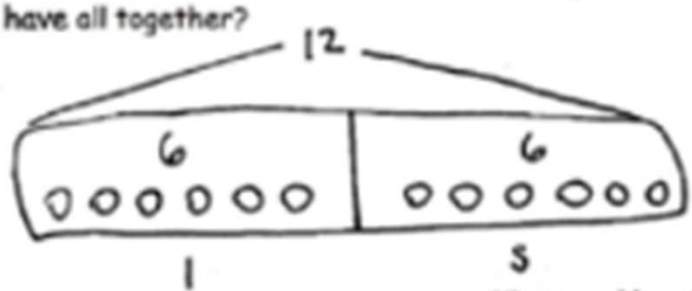

Kiana caught 6 lizards. Her brother caught 6 snakes. How many reptiles do they have all together?

$6 + 6 = \boxed{12}$

Kiana and her brother have 12 reptiles.

3.

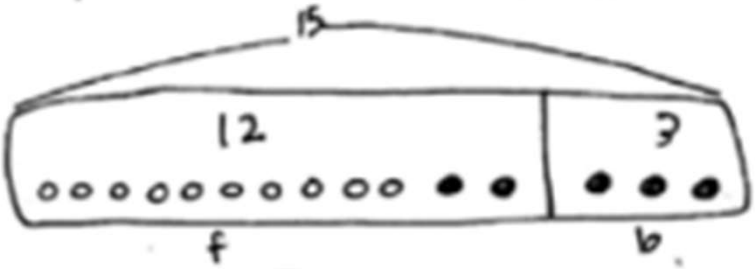

Anton's team has 12 soccer balls on the field and 3 soccer balls in the coach's bag. How many soccer balls does Anton's team have?

$12 + 3 = \boxed{15}$

Anton's team has 15 soccer balls.

Addition Word Problem Worksheets

4.

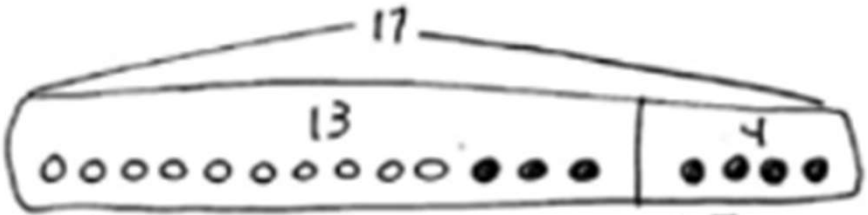

Emi had 13 friends over for dinner. Four more friends came over for cake. How many friends came over to Emi's house?

$13 + 4 = \boxed{17}$

There were 17 friends.

5.

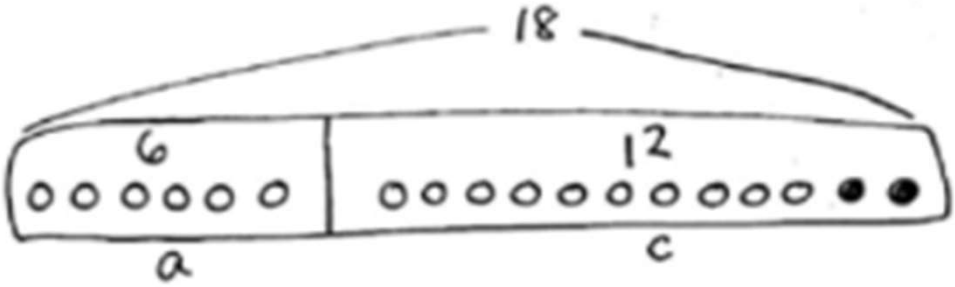

Six adults and 12 children were swimming in the lake. How many people were swimming in the lake?

$12 + 6 = \boxed{18}$

There were 18 people swimming in the lake.

6.

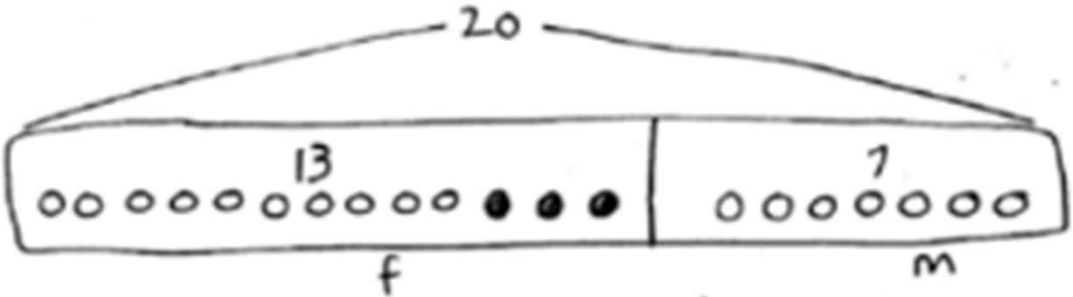

Rose has a vase with 13 flowers. She puts 7 more flowers in the vase. How many flowers are in the vase?

$13 + 7 = \boxed{20}$

There are 20 flowers in the vase.