Addition to 7 Worksheets

Name _____ Date _____

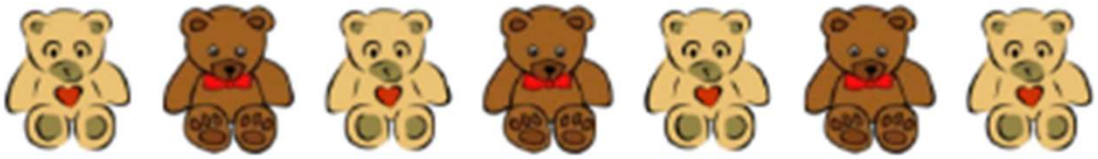

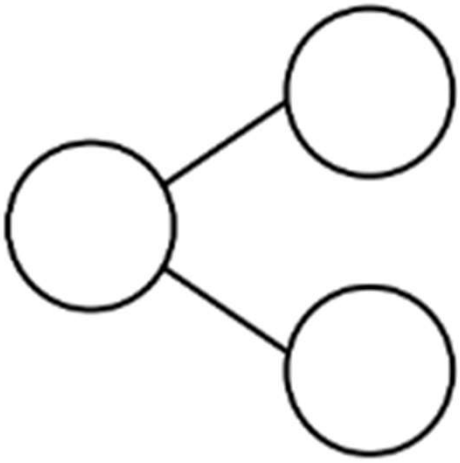

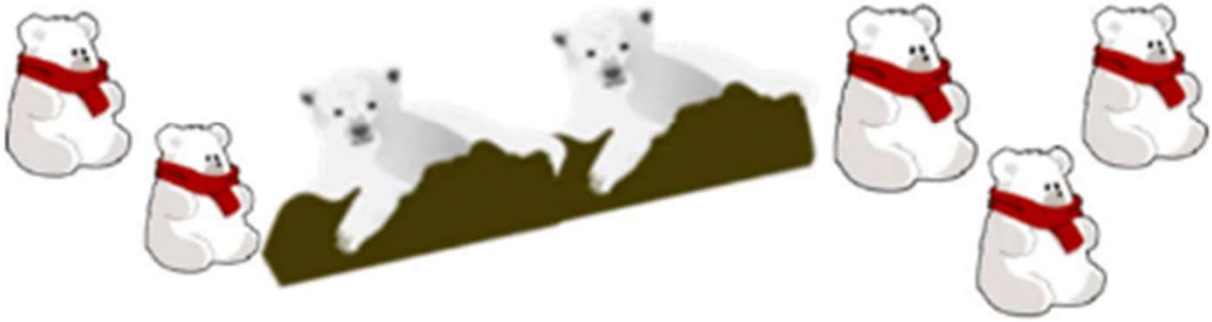

There are 7 bears. 3 bears have bowties. 4 bears have hearts. Fill in the number sentences and the number bond.

☐ = ☐ + ☐

☐ + ☐ = ☐

5 bears have scarves on, and 2 do not. There are 7 bears.
Write a number sentence that tells about the bears.

☐ = ☐ + ☐

Addition to 7 Worksheets

Name _____ Date _____

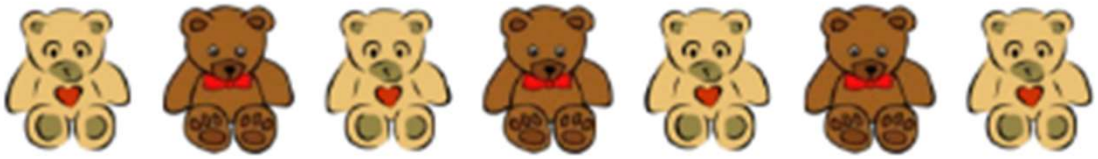

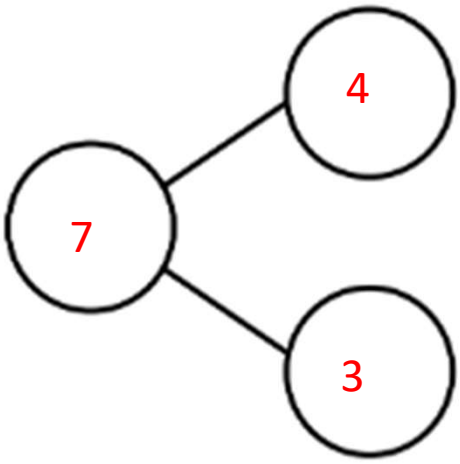

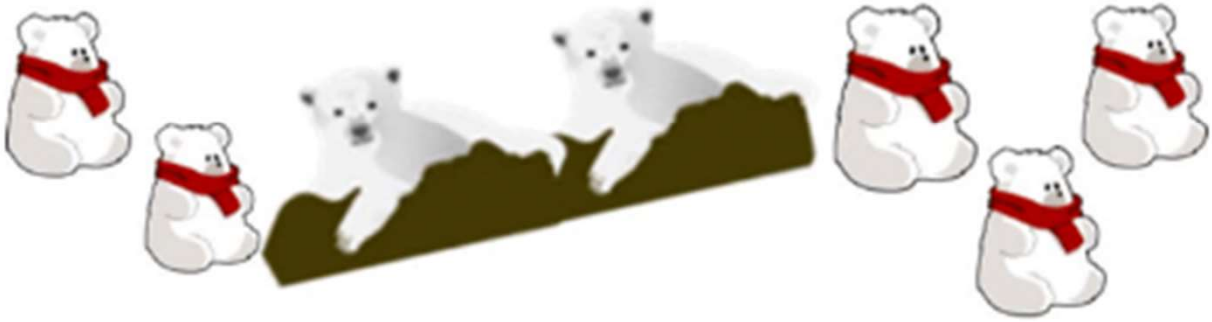

There are 7 bears. 3 bears have bowties. 4 bears have hearts. Fill in the number sentences and the number bond.

7 = 4 + 3

4 + 3 = 7

5 bears have scarves on, and 2 do not. There are 7 bears.
Write a number sentence that tells about the bears.

7 = 5 + 2