2D Shapes Worksheets

1.

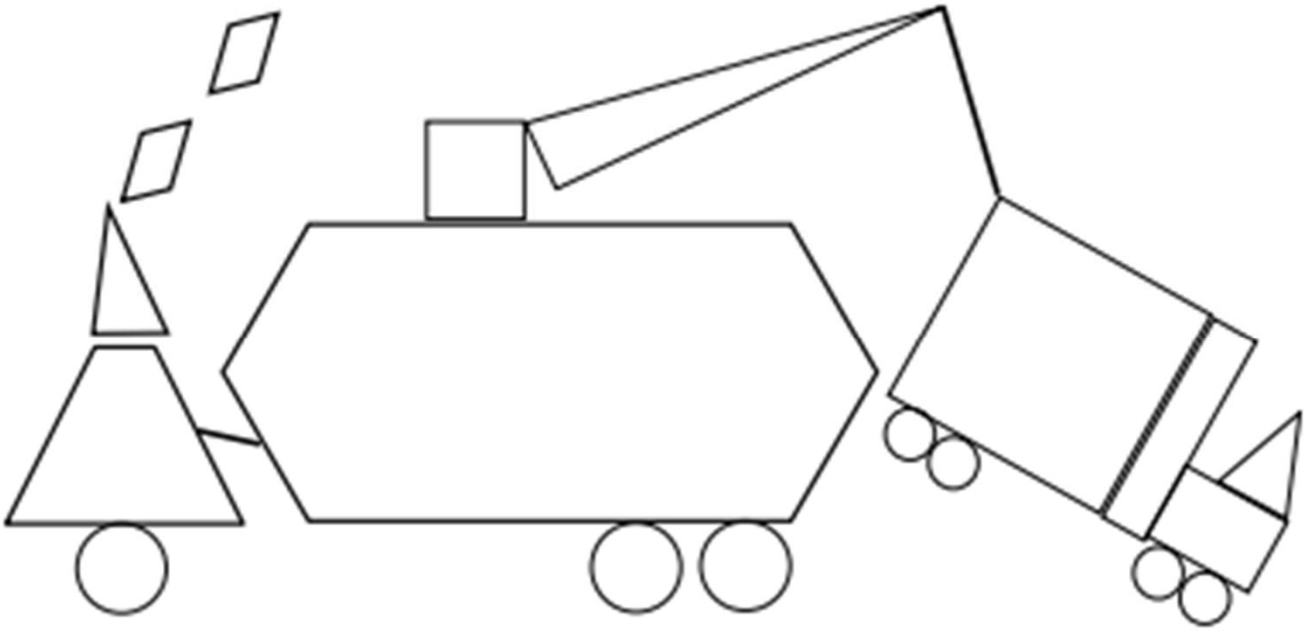

Use the key to color the shapes. Write how many of each shape are in the picture. Whisper the name of the shape as you work.

a. RED - 4-sided shapes: _____

b. GREEN - 3-sided shapes: _____

c. YELLOW - 5-sided shapes: _____

d. BLACK - 6-sided shapes: _____

e. BLUE - shape with 0 corners: _____

2D Shapes Worksheets

2.

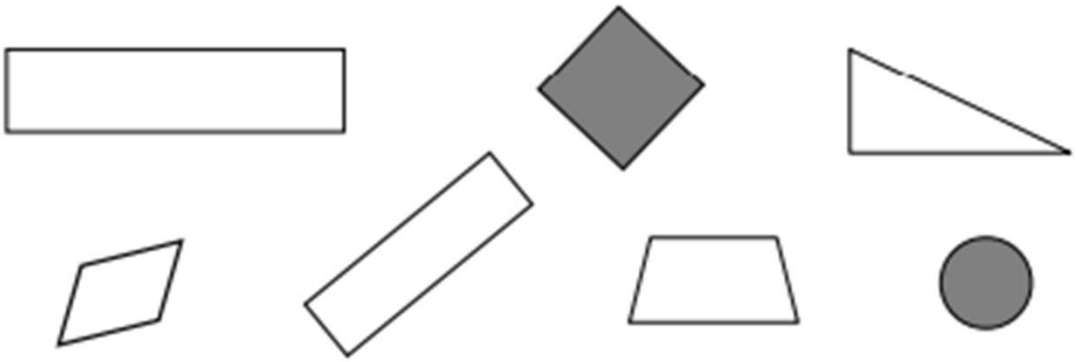

Circle the shapes that are rectangles.

3.

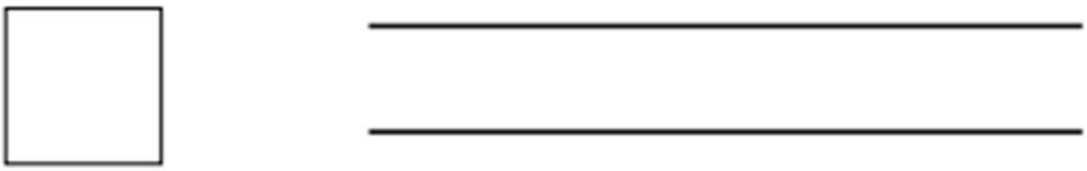

Is the shape a rectangle? Explain your thinking.

2D Shapes Worksheets

1. Use the key to color the shapes. Write how many of each shape are in the picture. Whisper the name of the shape as you work.

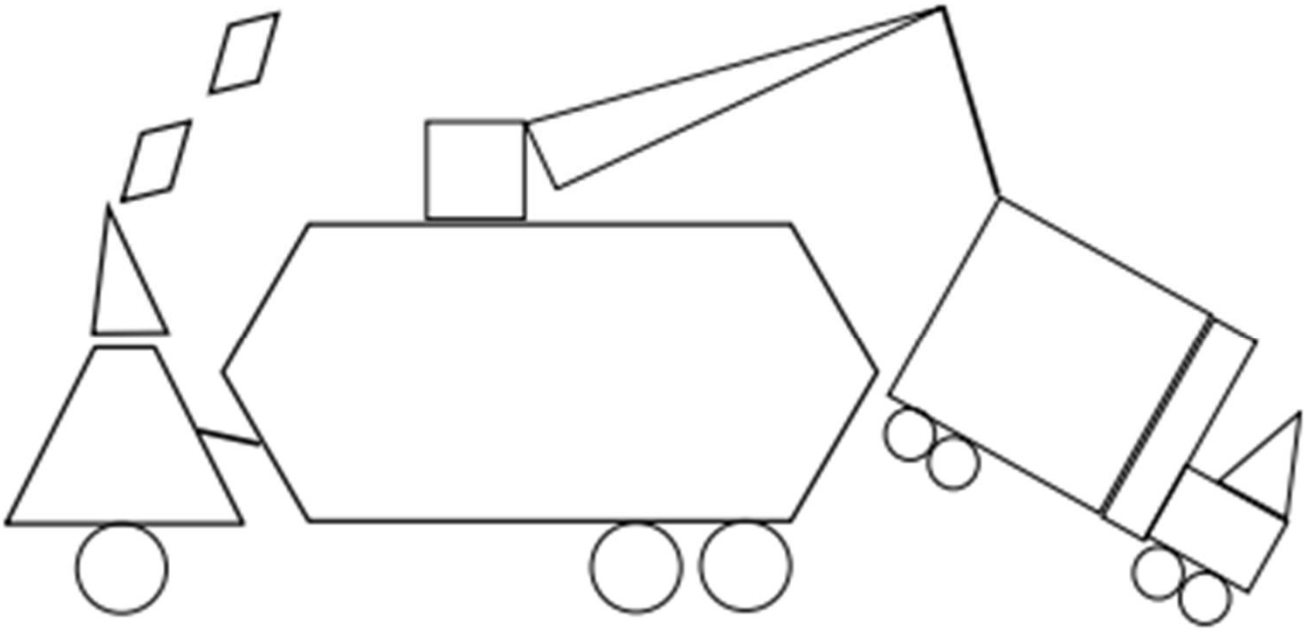

a. RED - 4-sided shapes: 7

b. GREEN - 3-sided shapes: 3

c. YELLOW - 5-sided shapes: 0

d. BLACK - 6-sided shapes: 1

e. BLUE - shape with 0 corners: 7

2D Shapes Worksheets

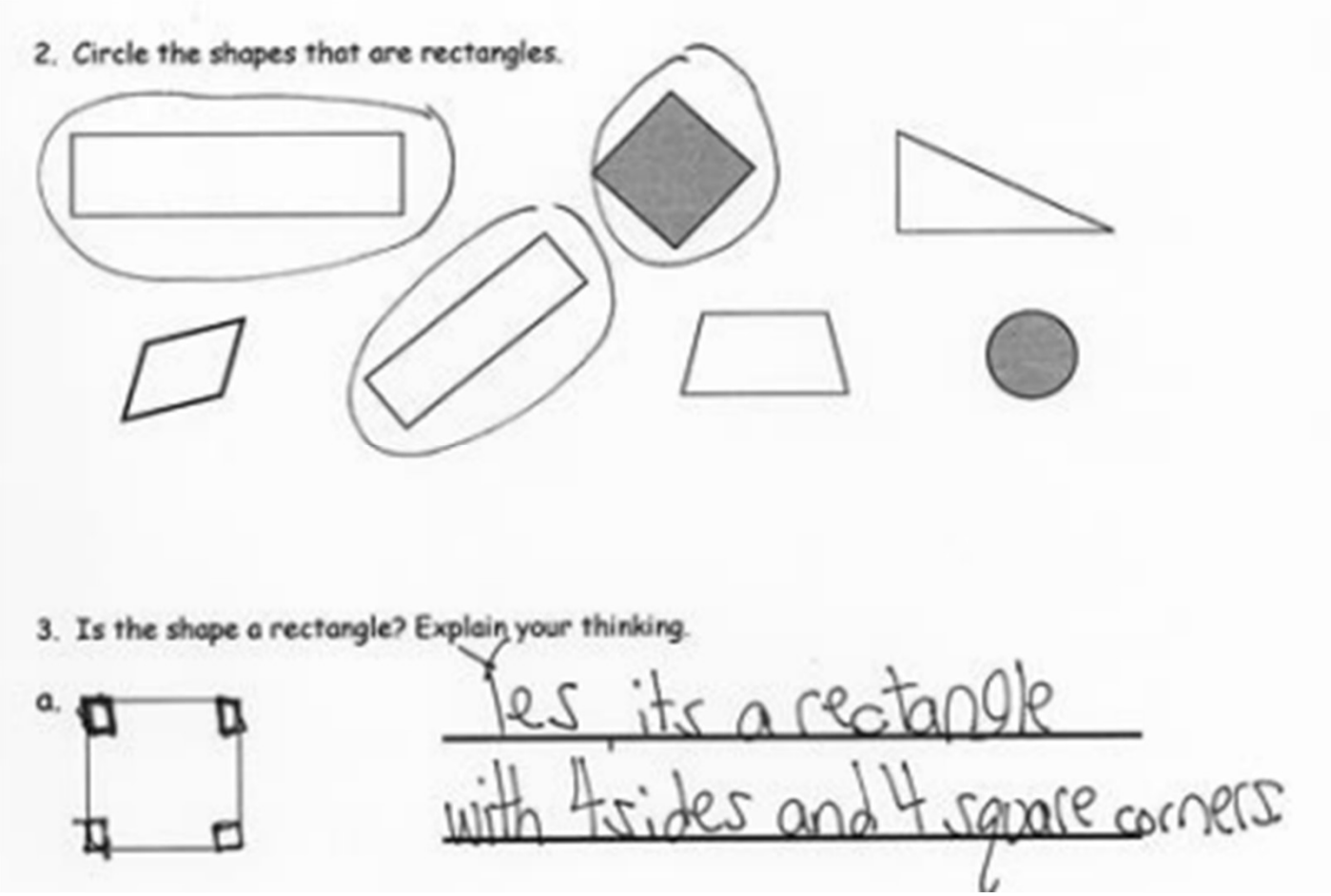
2. Circle the shapes that are rectangles.

3. Is the shape a rectangle? Explain your thinking.

a.

Yes, its a rectangle with 4 sides and 4 square corners